Comparing Numbers and Objects

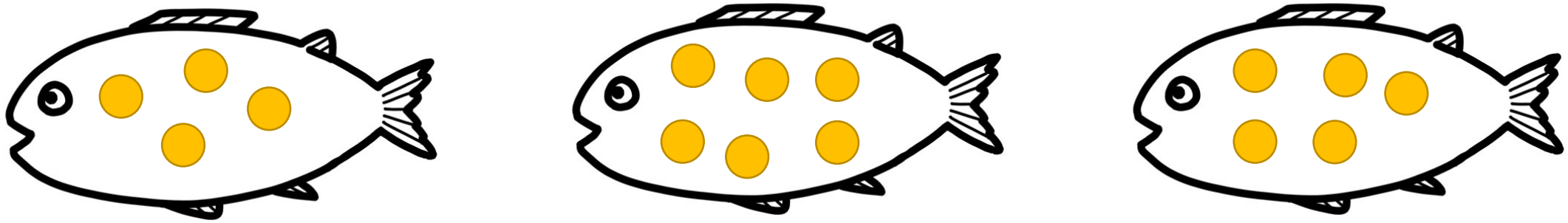

Circle the fish with the most yellow dots

Circle the largest number

8 10 3 14

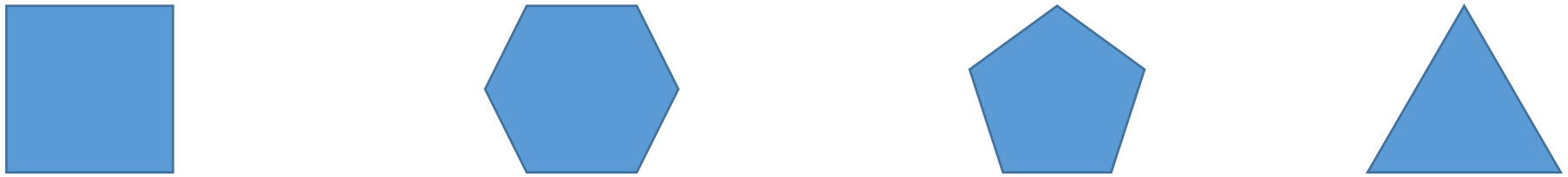

Circle the shape that has the most sides