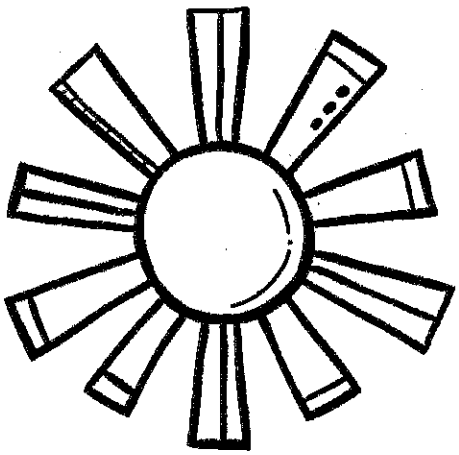

third grade
Math review

name: _____

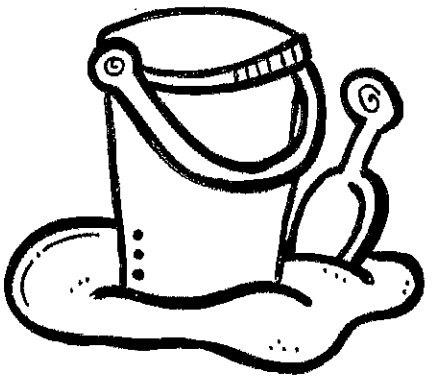

©brittany&lindsey

round to the nearest ten

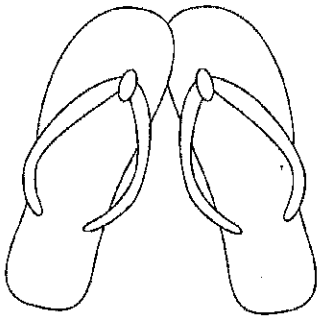

49		53	
68		46	
72		89	
98		183	
105		206	
334		455	
652		907	

©brittany&lindsey

Draw lines to divide the shapes into equal parts

Then color $\frac{1}{4}$ of each shape

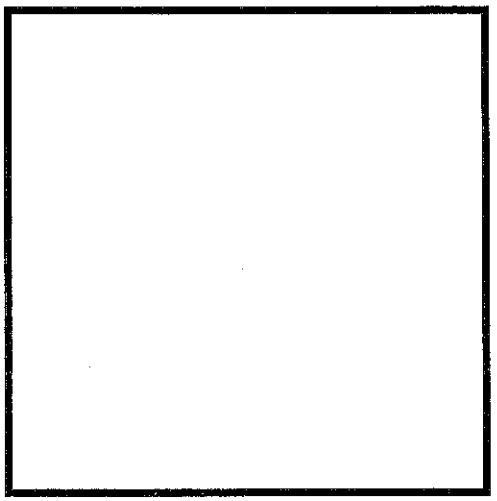

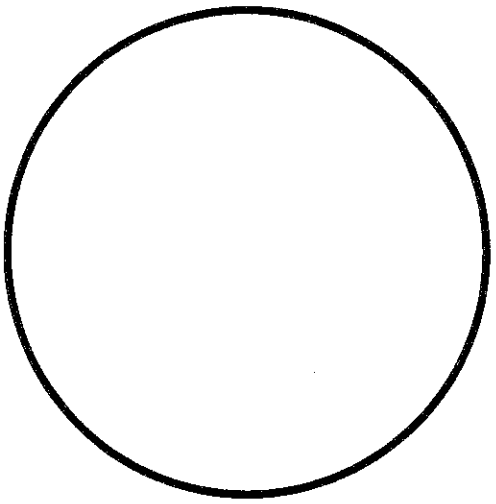

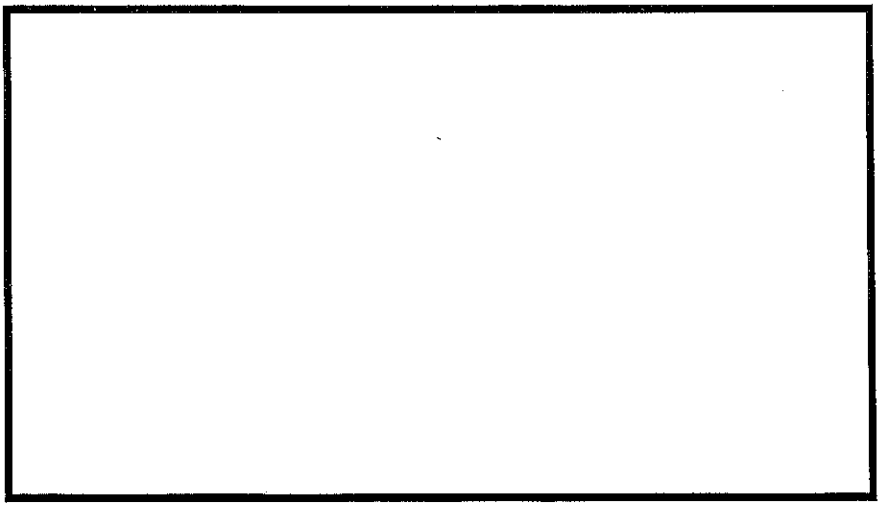

©brittany&lindsey

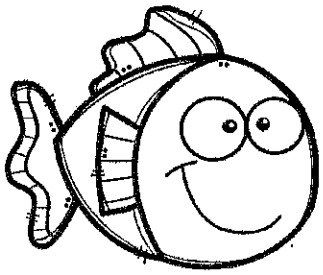

Addition Practice

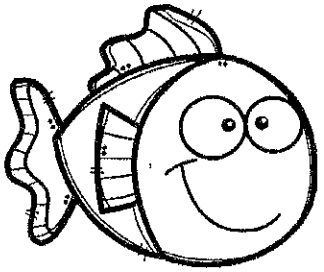

405 + 115 =	490 + 282 =
510 + 220 =	548 + 300 =
675 + 225 =	718 + 171 =

©brittany&lindsey

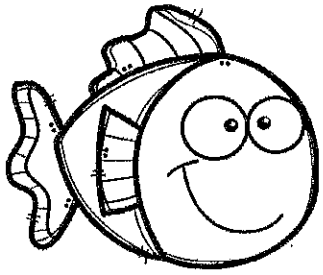

Subtraction Practice

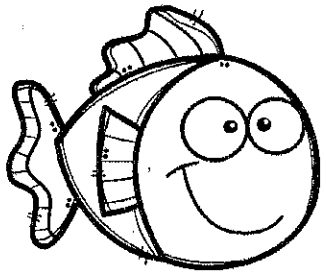

400 - 250 =	590 - 380 =
710 - 120 =	358 – 343 =
805 - 467 =	998 - 499 =

©brittany&lindsey

Fill in the blanks to make each equation true

6 x ☐ = 36	32 = 8 x ☐	4 x 7 = ☐
14 = ☐ x 2	49 = ☐ x 7	6 x 8 = ☐
5 x ☐ = 25	10 = 5 x ☐	9 x 9 = ☐
☐ x 4 = 16	45 = ☐ x 9	3 x 3 = ☐
☐ x 7 = 42	55 = 5 x ☐	8 x 8 = ☐

©brittany&lindsey

Fill in the blanks to make each equation true

$30 \div \square = 6$	$8 = 32 \div \square$	$28 \div 7 = \square$
$24 \div \square = 4$	$7 = \square \div 3$	$56 \div 8 = \square$
$35 \div \square = 7$	$10 = 100 \div \square$	$49 \div 7 = \square$
$\square \div 4 = 3$	$6 = 12 \div \square$	$12 \div 3 = \square$
$\square \div 2 = 8$	$50 \div \square = 5$	$32 \div 4 = \square$

©brittany&lindsey

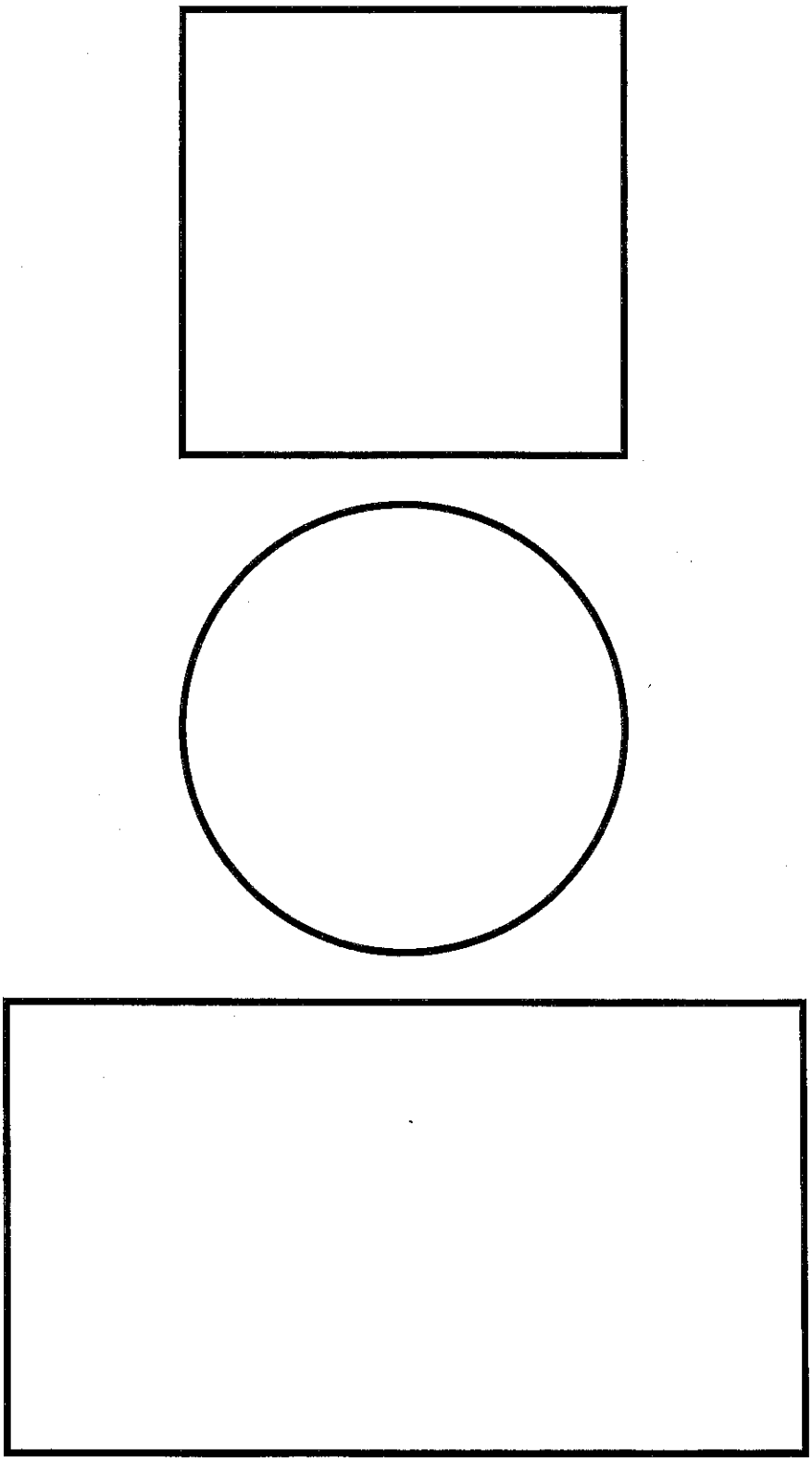

Draw lines to divide the shapes into equal parts

Then color $\frac{1}{2}$ of each shape

©brittany&lindsey

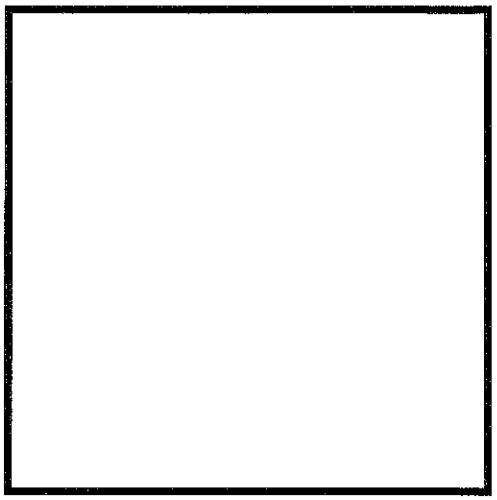

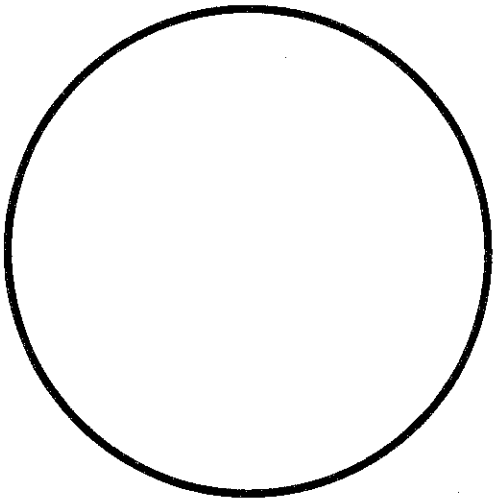

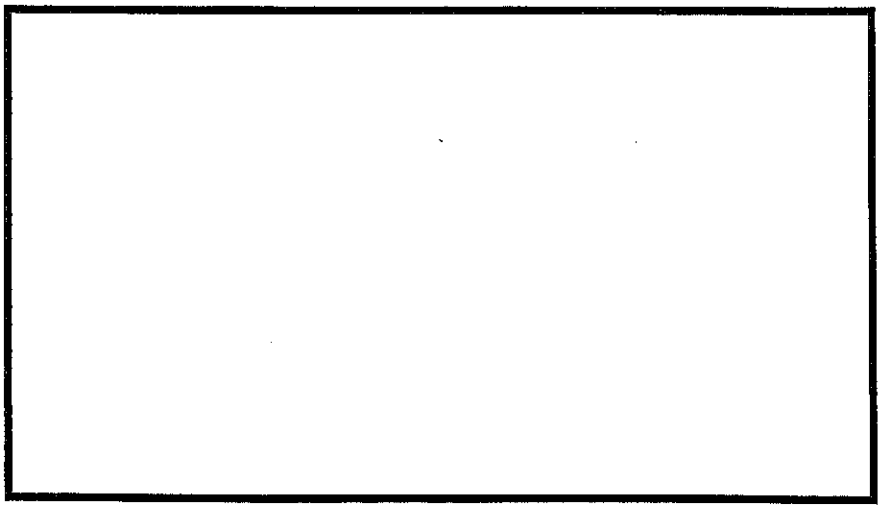

Draw lines to divide the shapes into equal parts

Then color $\frac{1}{3}$ of each shape

©brittany&lindsey

Fill in the missing fractions on the number line

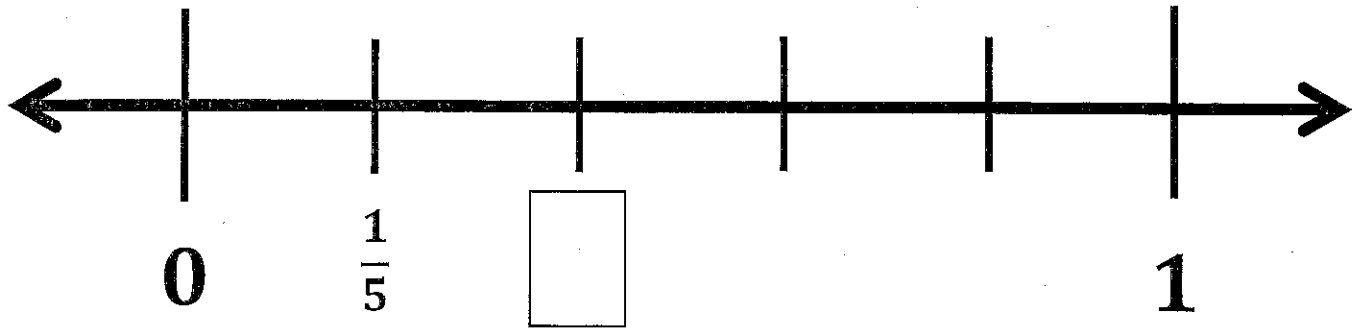

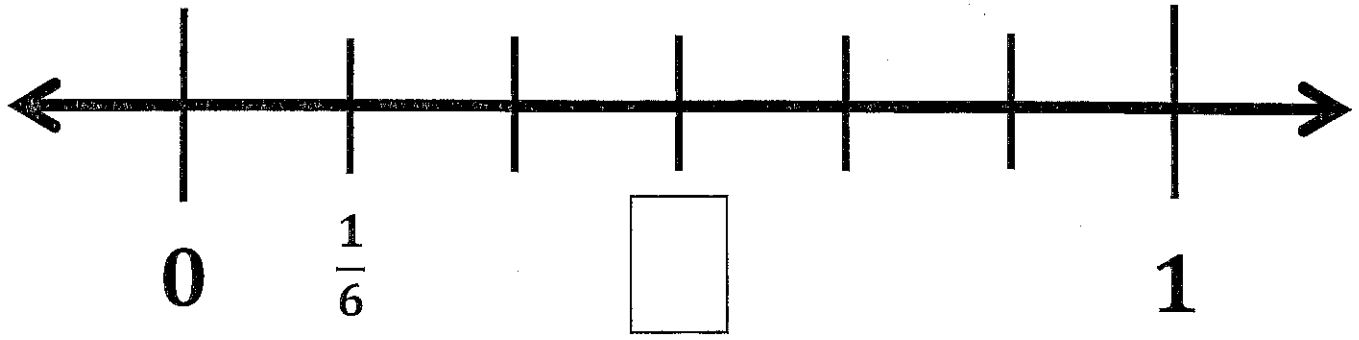

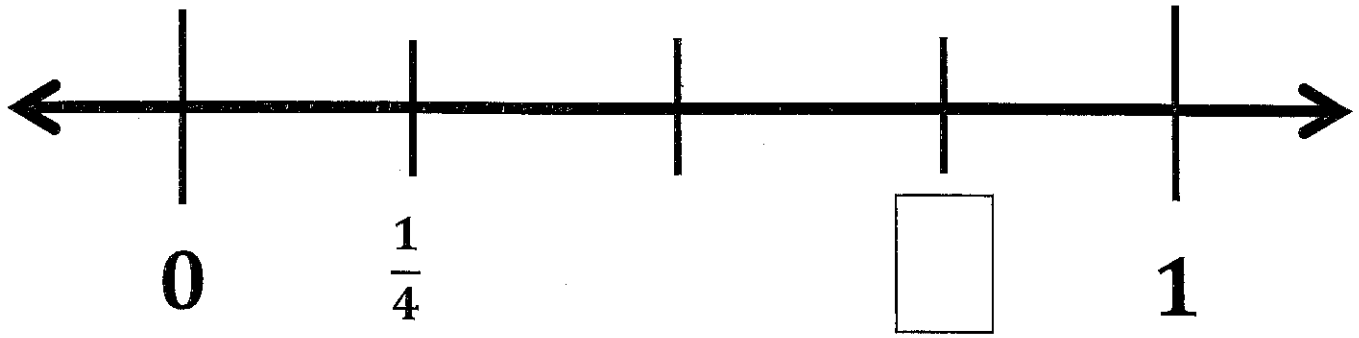

©brittany&lindsey

Fill in the missing fractions on the number line

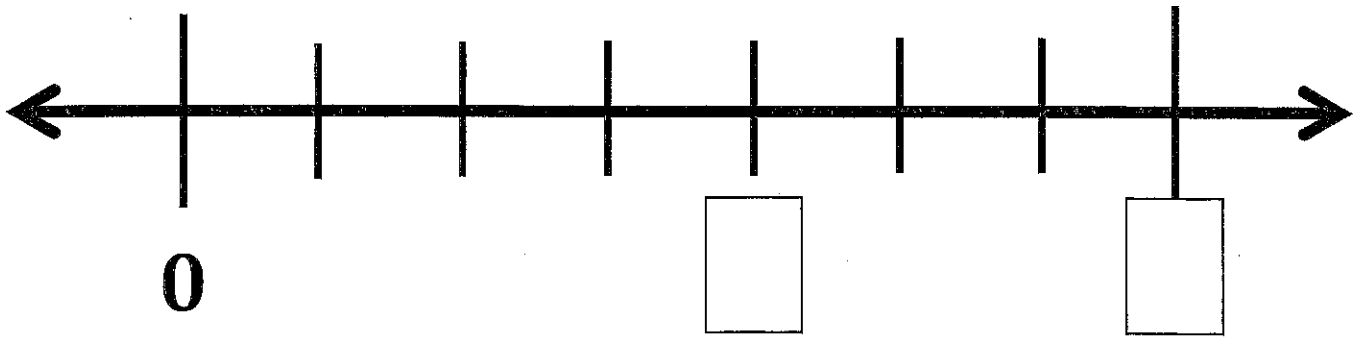

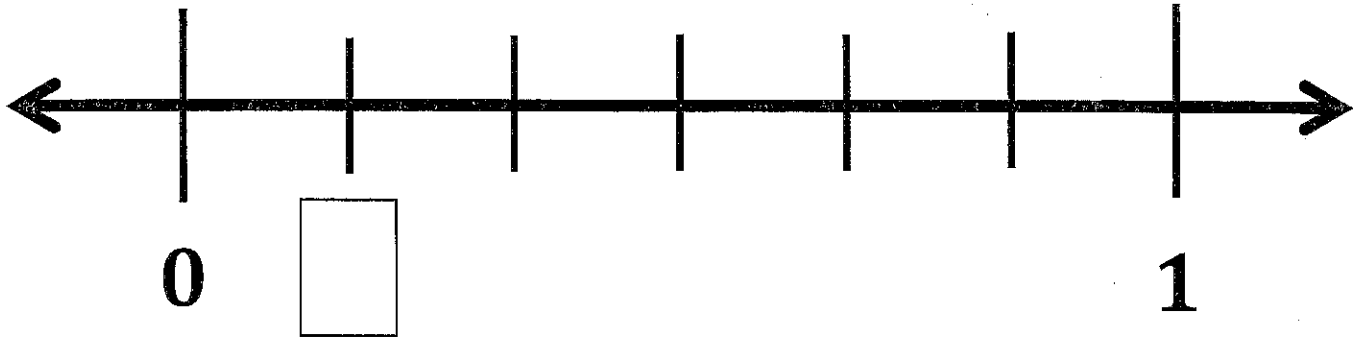

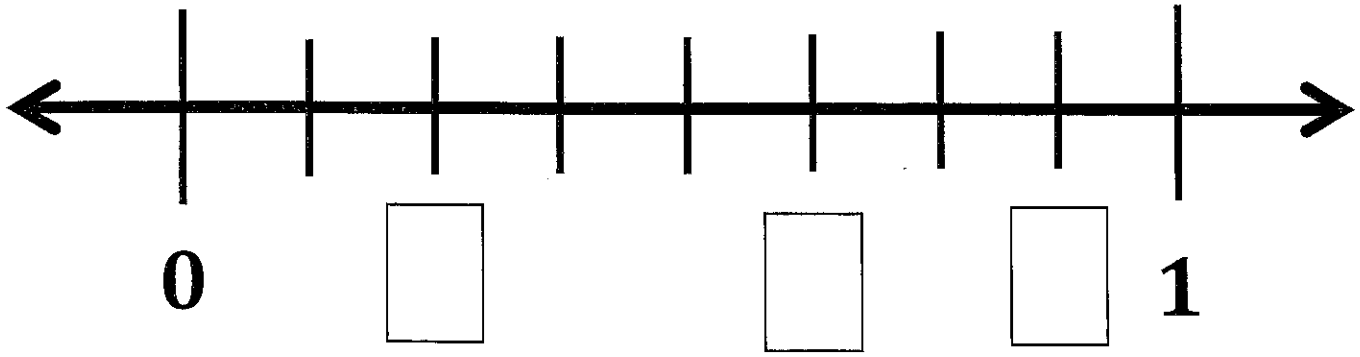

©brittany&lindsey

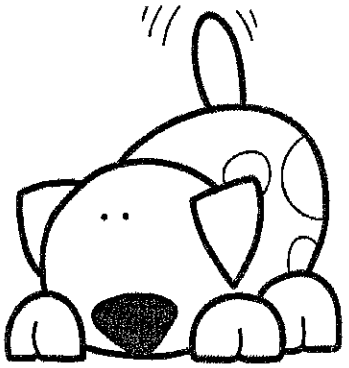

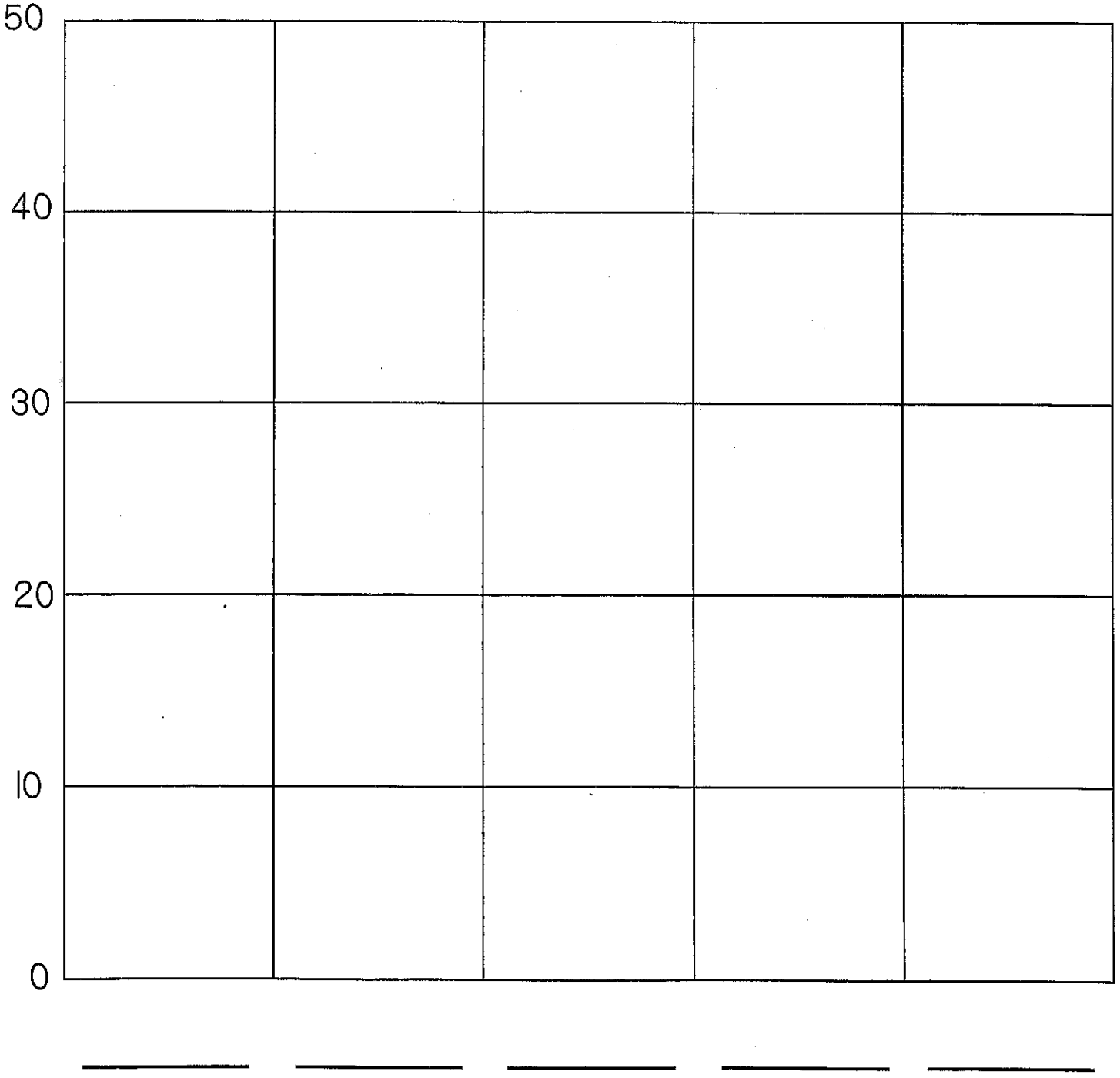

100 children were asked what their favorite pet was.
Create a bar graph using the responses below

Cat	20 students
Dog	40 students
Snake	10 students
Fish	15 students
Hamster	15 students

Complete the missing measurements

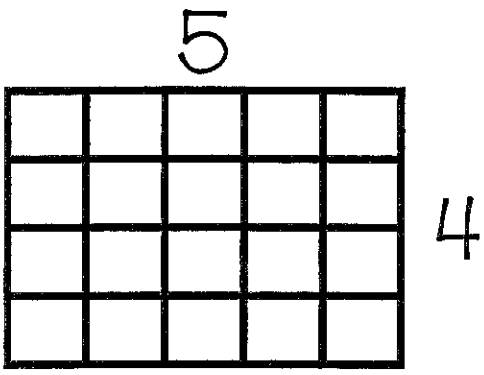

Area = ☐

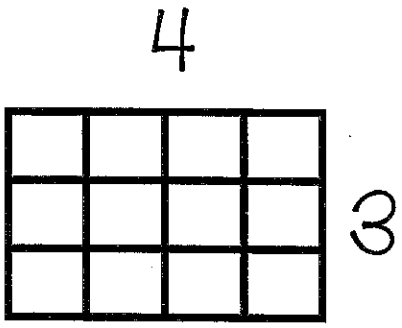

Area = ☐

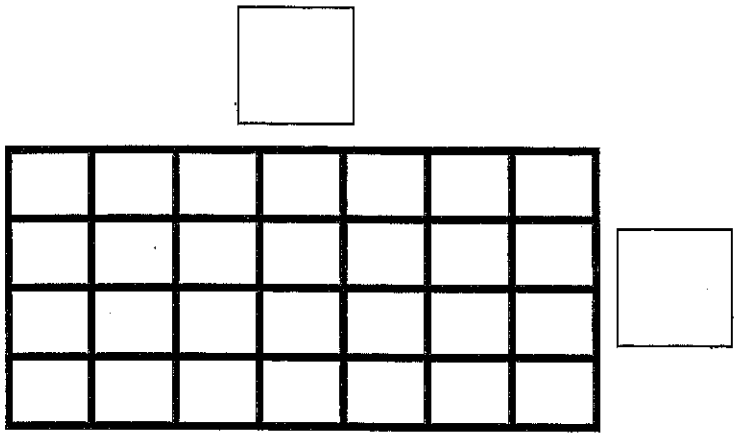

Area = 28

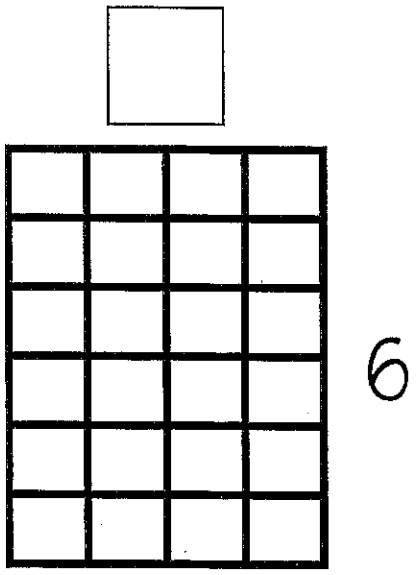

Area = ☐

@brittany&lindsey

Area & Perimeter

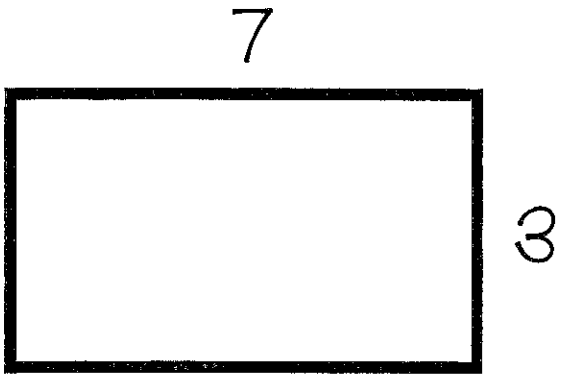

Area = ☐

Perimeter = ☐

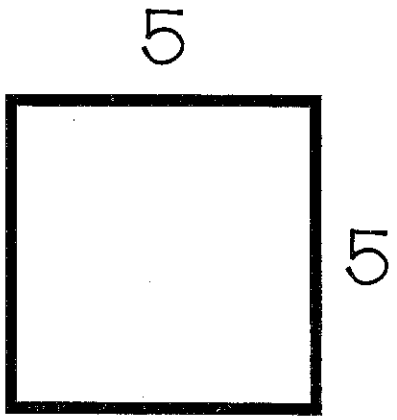

Area = ☐

Perimeter = ☐

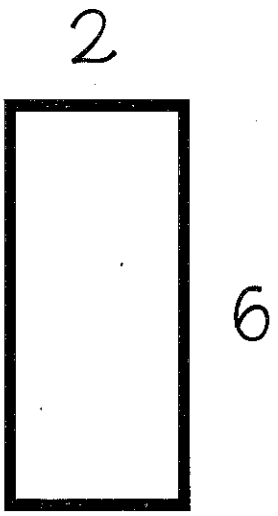

Area = ☐

Perimeter = ☐

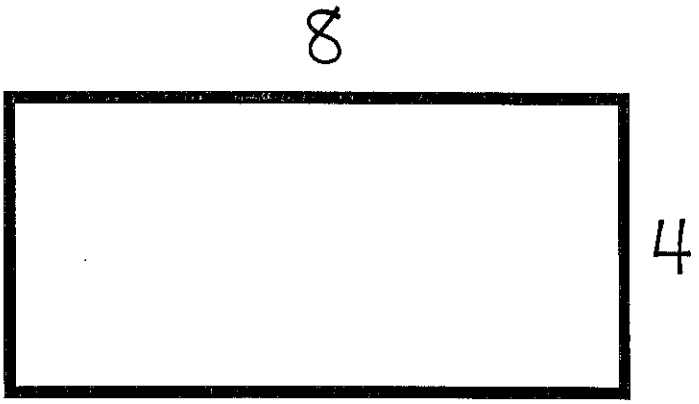

Area = ☐

Perimeter = ☐

©brittany&lindsey

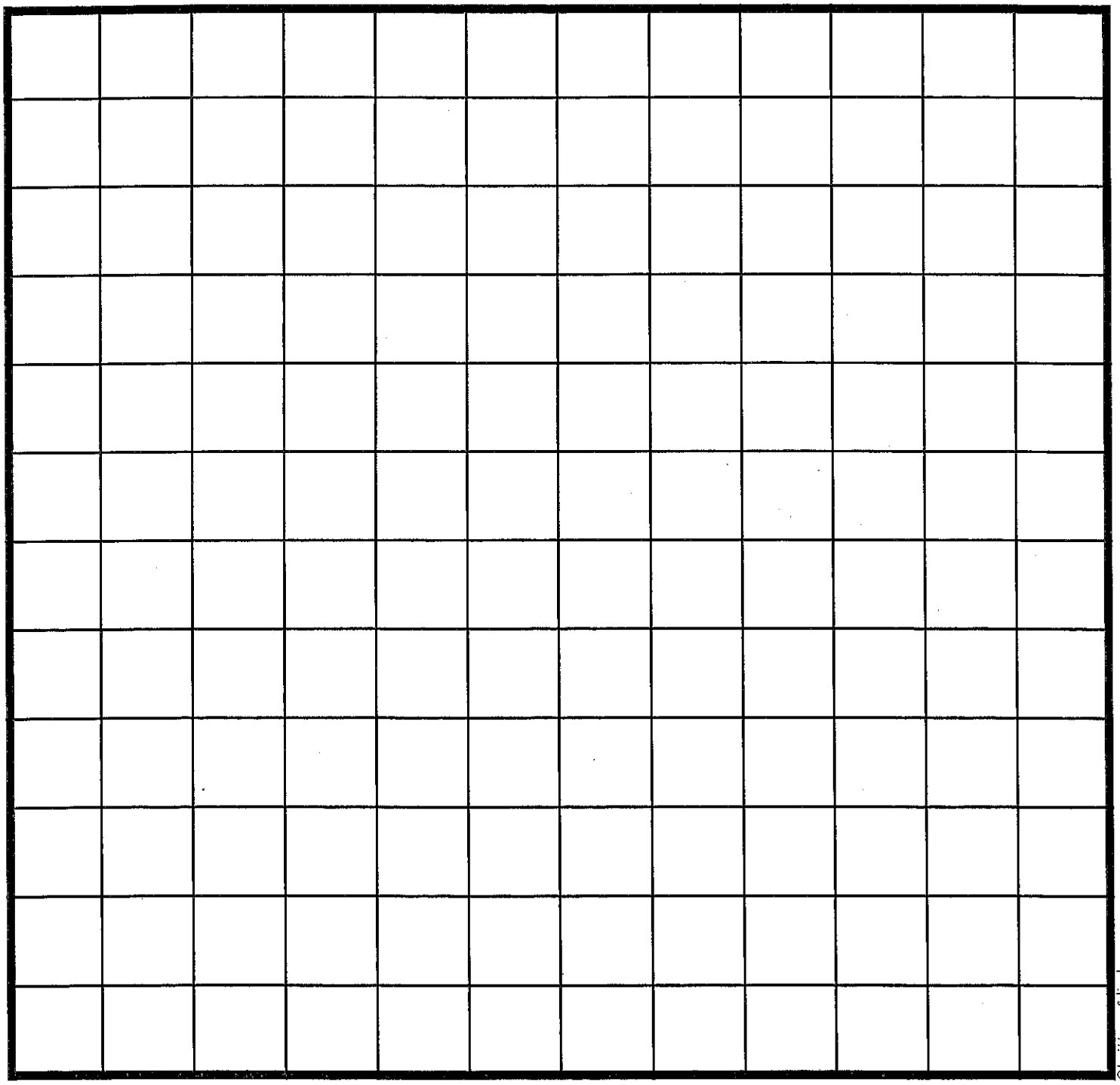

Color three different rectangles with an area of 12.
Write the equations below.

©brittany&lindsey

_ x _ = 12

_ x _ = 12

_ x _ = 12

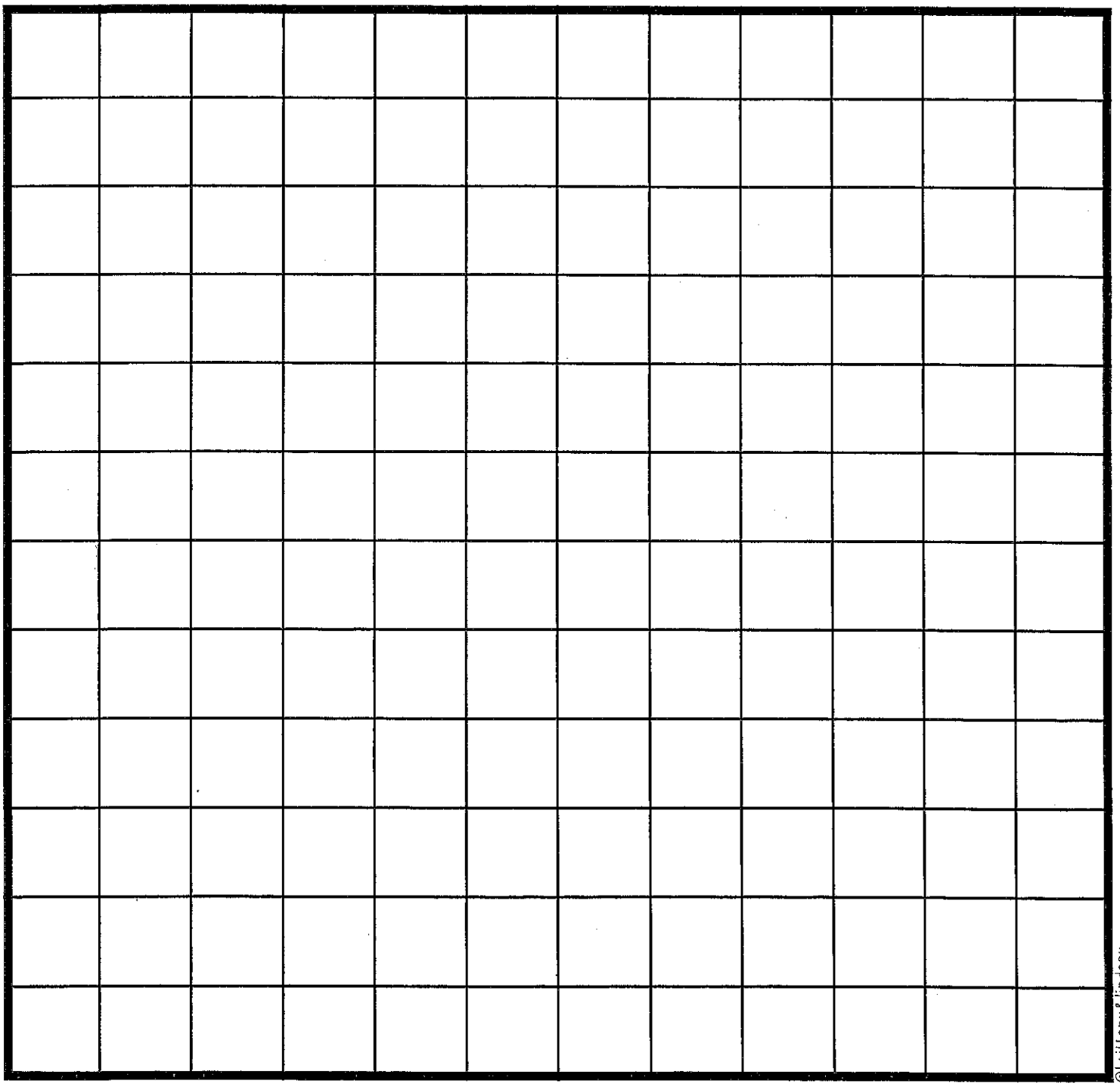

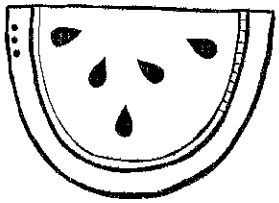

Color three different rectangles with an area of 24.
Write the equations below.

©brittany&lindsey

_ x _ = 24	_ x _ = 24	_ x _ = 24

Finish the Multiplication Chart

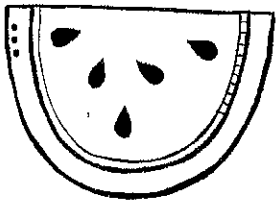

X	1	2	3	4	5	6	7	8	9	10
1	1	2		4	5	6		8	9	
2		4	6			12		16		20
3	3		9				21		27	
4	4	8		16					36	
5		10		20		30		40	45	
6	6		18			36		48		
7		14		28	35		49			
8			24		40				72	80
9		18						72	81	
10		20	30		50		70			100

©brittany&lindsey

round to the nearest hundred

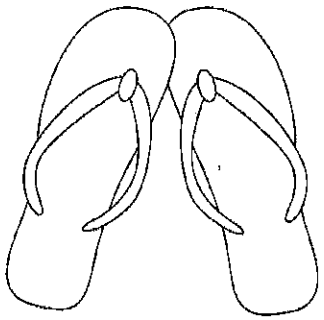

98		583	
115		606	
187		734	
1,140		1,236	
2,430		7,672	
9,490		5,499	
3,333		6,850	

©brittany&lindsey

Time Match

Draw lines to connect the time with the correct clock

5:20

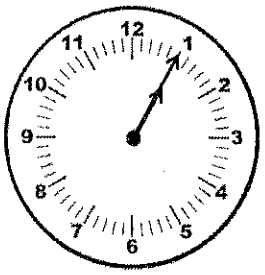

11:55

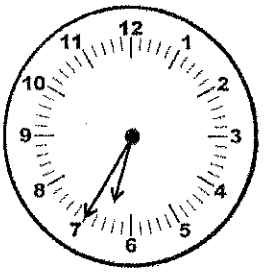

4:10

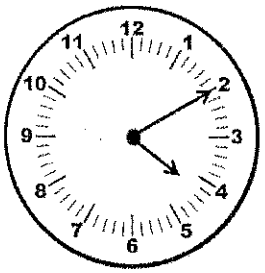

1:05

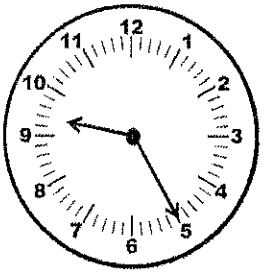

9:25

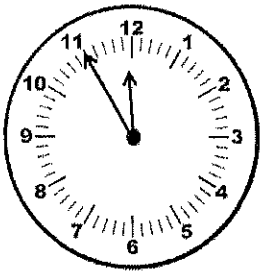

6:35

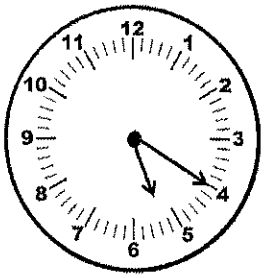

©brittany&lindsey

Build the Clocks

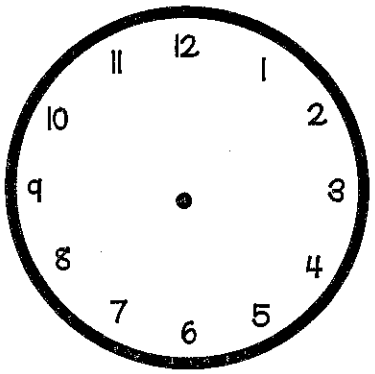

Draw arms on the clocks to show the correct time

4:10

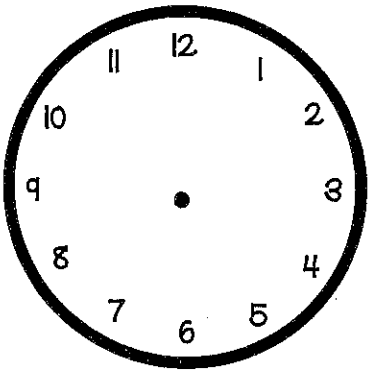

7:40

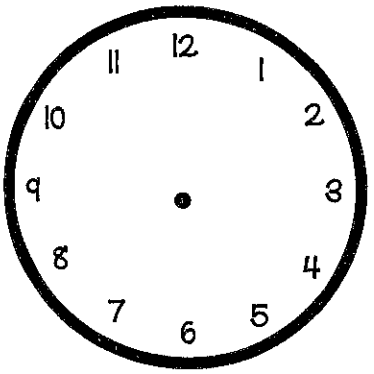

9:25

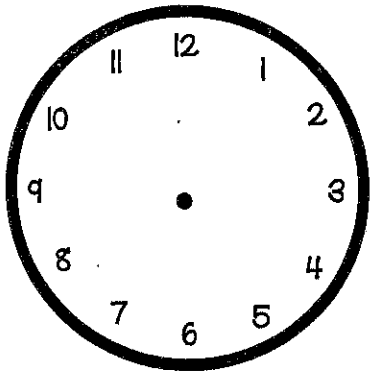

8:40

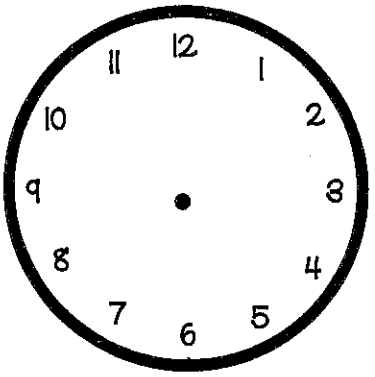

12:55

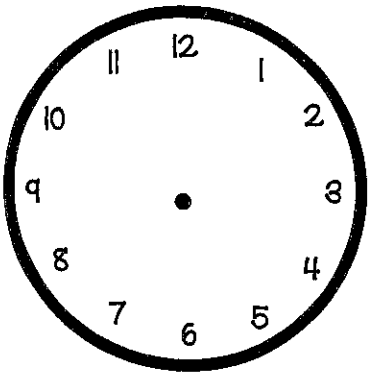

1:05

©brittany&lindsey

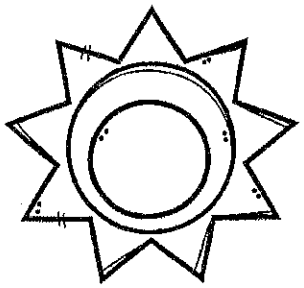

Summer Word Problems

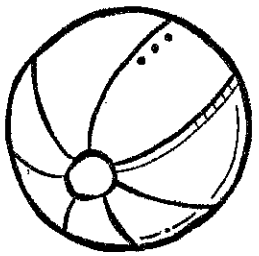

Jill planted five rows of watermelons in her garden, with the same number in each row. She planted a total of 35 watermelons. How many were in each row? (show your strategy)

Answer:

Jack ate 3 popsicles each day for the first 9 days of summer break. How many popsicles did Jack eat? (show your strategy)

Answer:

Ciara wants to buy a new bike for $125. She got $47 for her birthday, then earned $55 babysitting. How much more money does Ciara need to buy the bike? (show your strategy)

Answer:

©brittany&lindsey

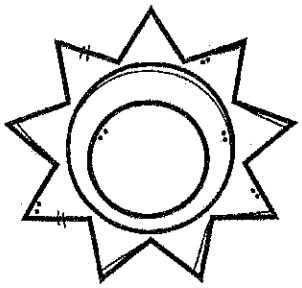

Summer Word Problems

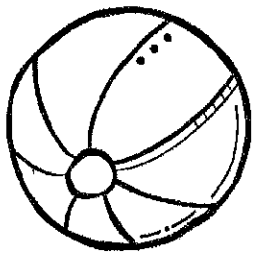

Max walked to the movie theatre to see a movie. It took him 12 minutes to walk there, and 12 minutes to walk home. The movie he watched was 1 hour and 30 minutes. How long was Max gone?
(show your strategy)

Answer:

Jackie was selling glasses of lemonade at the park. She sold 34 on Friday, 47 on Saturday, and 21 on Sunday. How many glasses of lemonade did Jackie sell? (show your strategy)

Answer:

Marcus walked his dog for 3 miles each day for 15 days. How many miles did Marcus walk? (show your strategy)

Answer:

©brittany&lindsey

Create your own word problems

Create a word problem for 7 x 4

Answer:

Create a word problem for 45 ÷ 9

Answer:

Create a word problem for 6 x 8

Answer:

©brittany&lindsey