11

Name _____ Date _____

Make like units. Then represent the equation with like units on the number line and add.

1.

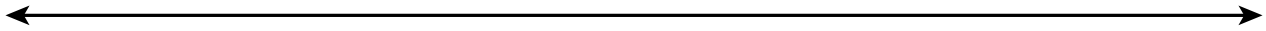

$2\frac{1}{2} + 1\frac{1}{3} = 2\frac{\square}{\square} + 1\frac{\square}{\square} = \_\_\_\_$

$\frac{1}{2} = \frac{1 \times \square}{2 \times \square} = \frac{\square}{\square}$

$\frac{1}{3} = \frac{1 \times \square}{3 \times \square} = \frac{\square}{\square}$

© Great Minds PBC

2. $1\frac{3}{4} + 3\frac{2}{3} = 1\frac{\square}{\square} + 3\frac{\square}{\square} = \_\_\_\_$

$\frac{3}{4} = \frac{3 \times \square}{4 \times \square} = \frac{\square}{\square}$

$\frac{2}{3} = \frac{2 \times \square}{3 \times \square} = \frac{\square}{\square}$

Make like units and then add.

3. $3\frac{1}{5} + 2\frac{1}{2} = 3 + \frac{1 \times \square}{5 \times \square} + 7 + \frac{1 \times \square}{2 \times \square}$

$= 3 + 2 + \frac{\square}{\square} + \frac{\square}{\square}$

$= \_\_\_\_ + \_\_\_\_$

$= \_\_\_\_$

4. $4\frac{2}{6} + 7\frac{1}{4} = 4 + \frac{2 \times \square}{6 \times \square} + 7 + \frac{1 \times \square}{4 \times \square}$

$= 4 + 7 + \frac{\square}{\square} + \frac{\square}{\square}$

$= \_\_\_\_ + \_\_\_\_$

$= \_\_\_\_$

© Great Minds PBC

Add. Use the arrow way or a number bond to help you make the next whole number.

5. $4\frac{5}{7} + 1\frac{1}{2} = 4\frac{\square}{\square} + 1\frac{\square}{\square} =$ _____

6. $3\frac{4}{5} + 1\frac{3}{4} = 3\frac{\square}{\square} + 1\frac{\square}{\square} =$ _____

7. $6\frac{2}{5} + 2\frac{2}{3} = 6\frac{\square}{\square} + 2\frac{\square}{\square} =$ _____

8. $4\frac{5}{6} + 7\frac{5}{9} = 4\frac{\square}{\square} + 7\frac{\square}{\square} =$ _____

Add.

9. $2\frac{1}{2} + 1\frac{4}{9} =$ _____

10. $1\frac{3}{5} + 1\frac{1}{2} =$ _____

© Great Minds PBC

11. $\frac{13}{8} + 2\frac{1}{3} =$ _____

12. $5\frac{1}{4} + 8\frac{9}{10} =$ _____

Use the Read–Draw–Write process to solve the problem.

13. Adesh spends $5\frac{3}{4}$ hours in school. He spends $1\frac{1}{3}$ hours at his piano lesson. How many hours does Adesh spend in school and at his piano lesson in all?

© Great Minds PBC