7

Name _____ Date _____

Round each number to the given place value. Show your thinking on the number line.

1.

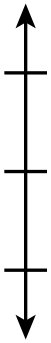

Nearest one

2.4 ≈ _____

2.

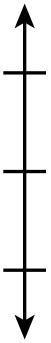

Nearest tenth

0.38 ≈ _____

3.

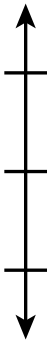

Nearest hundredth

2.169 ≈ _____

© Great Minds PBC