Garia Academy (Model)

An English Medium Co-Educational Senior Secondary School

HQ. Garia Hathai, Atharabla

Udaipur, Gomati, Tripura

Class – Kg: -II,

Subject – Mathematic Assignment Question & Solved Answer for Annual Examination

Q.A. Write the number from 1 to 100.

Q.B. Write the number name from 1 to 100.

Q.C. Write the multiplication table of '1 to 8'.

Q.D. Name the same days of the week?

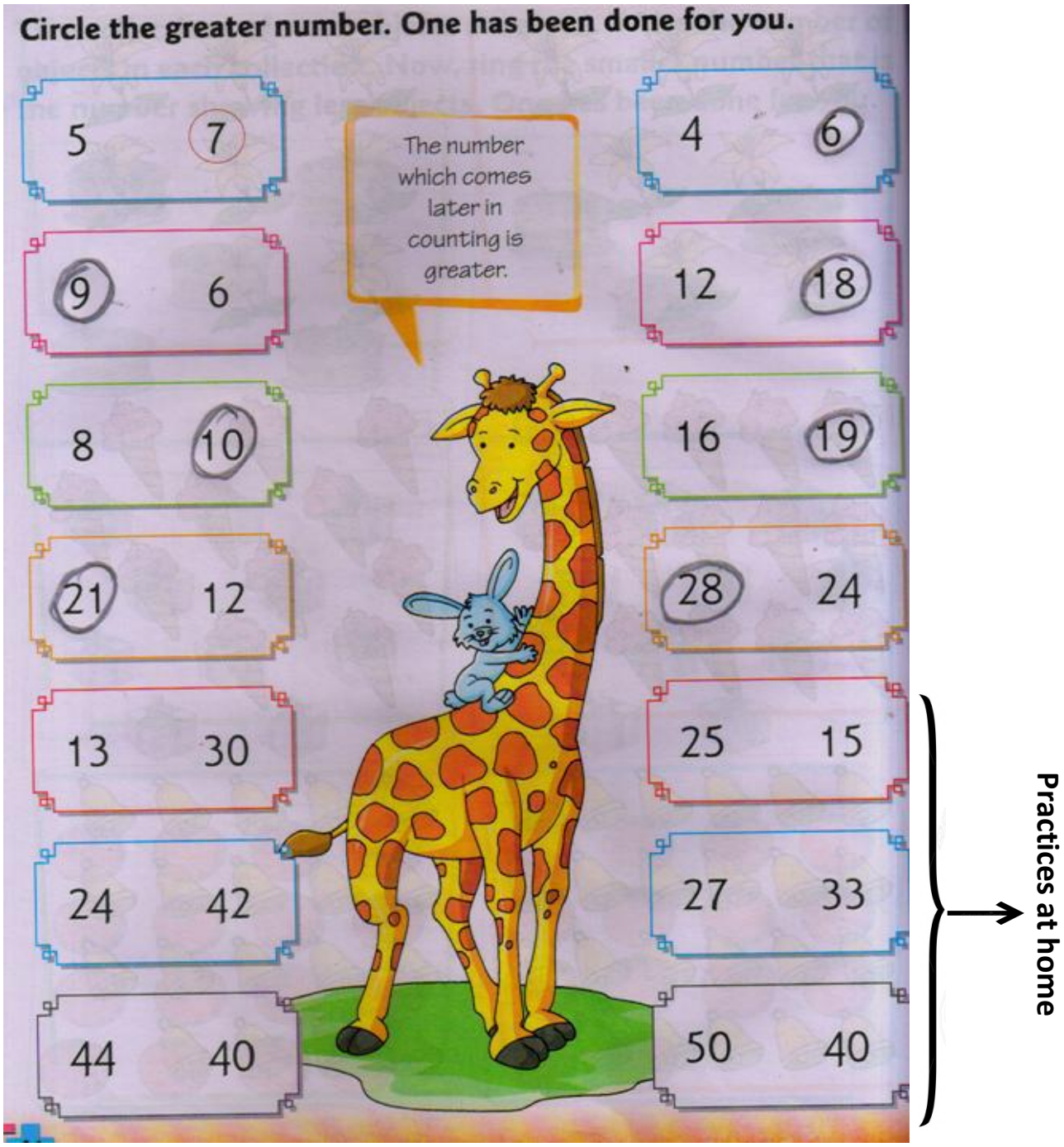

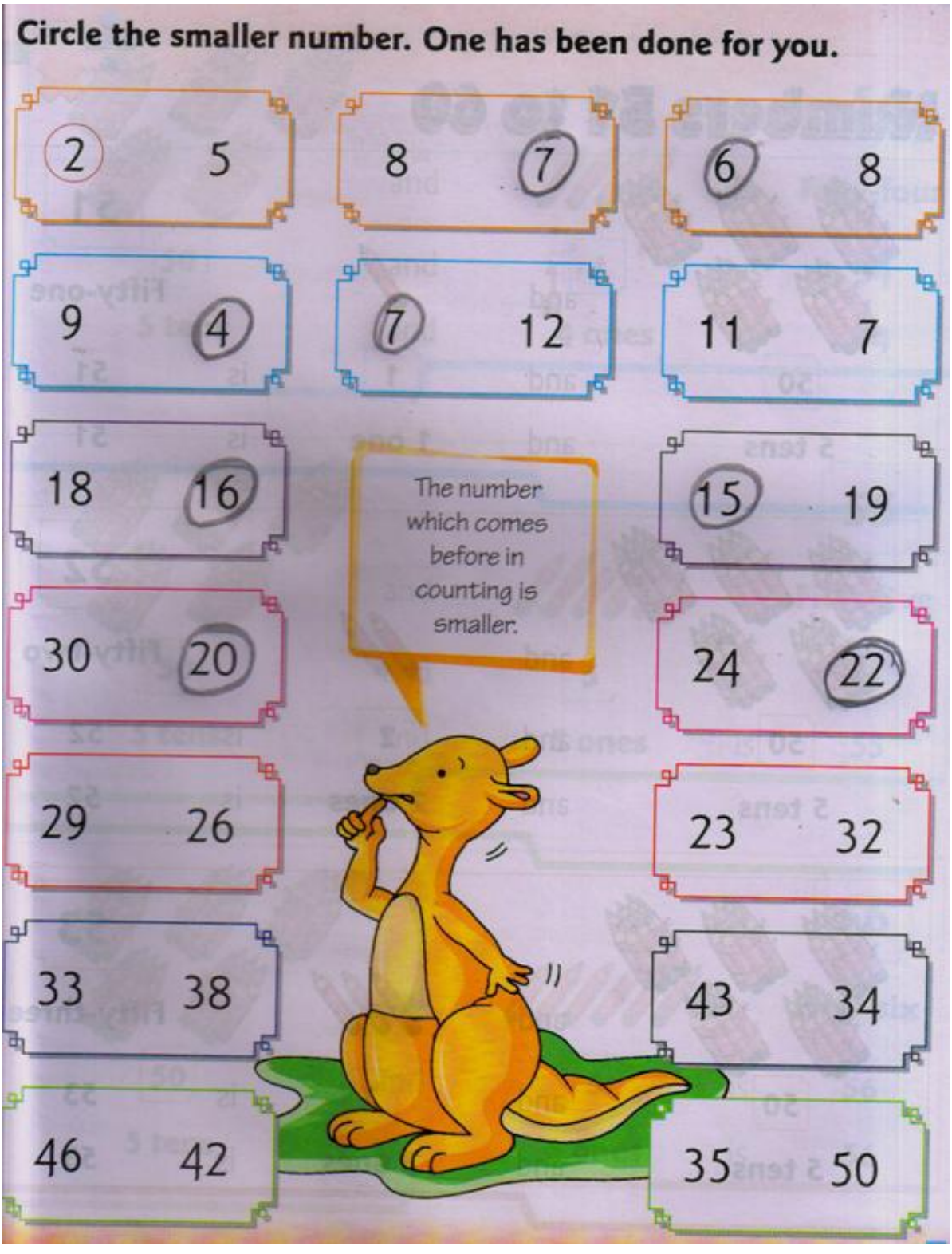

Q.E. Write the twelve months of the years?

Circle the smaller number. One has been done for you.

2 5

8 7

6 8

9 4

7 12

11 7

18 16

15 19

30 20

24 22

29 26

23 32

33 38

43 34

46 42

35 50

The number which comes before in counting is smaller.

Practices at Home

Practices at Home

Before – After – Between

Write the number that comes just before:

73 74	52 53	90 91
64 65	50 51	79
99	96	70

Write the number that comes just after:

80 81	87 88	55 56
92 93	76	
74	60	89

Blank circle practices at home

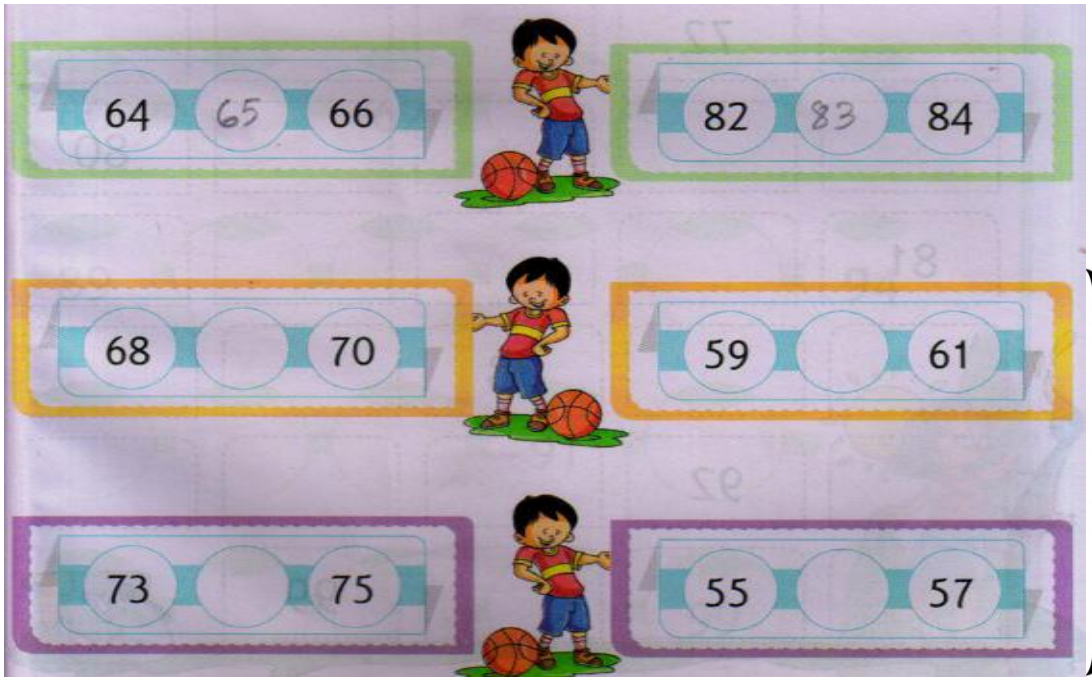

Write the number that comes in between the given numbers.

51 52 53	97 98 99
70 71 72	66 67 68

Practices at home →

Comparison of Numbers

To compare numbers, we use the symbols > , < or =.

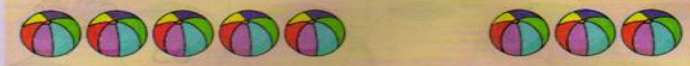

5 balls are more than 3 balls.
We say 5 is greater than 3 and write 5 > 3.
'>' is the symbol of greater than.

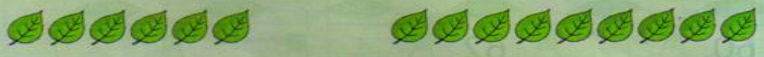

6 leaves are less than 9 leaves.
We say 6 is less than 9 and write 6 < 9.
'<' is the symbol of less than.

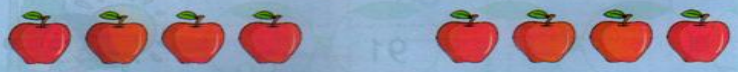

4 apples are equal to 4 apples.
We say 4 is equal to 4 and write 4 = 4.
'=' is the symbol of equal to.

Put the correct symbol >, < or = in the circle.

6 < 16	18 < 80	52 > 25
29 > 14	10 < 90	86 < 89

Practices at home

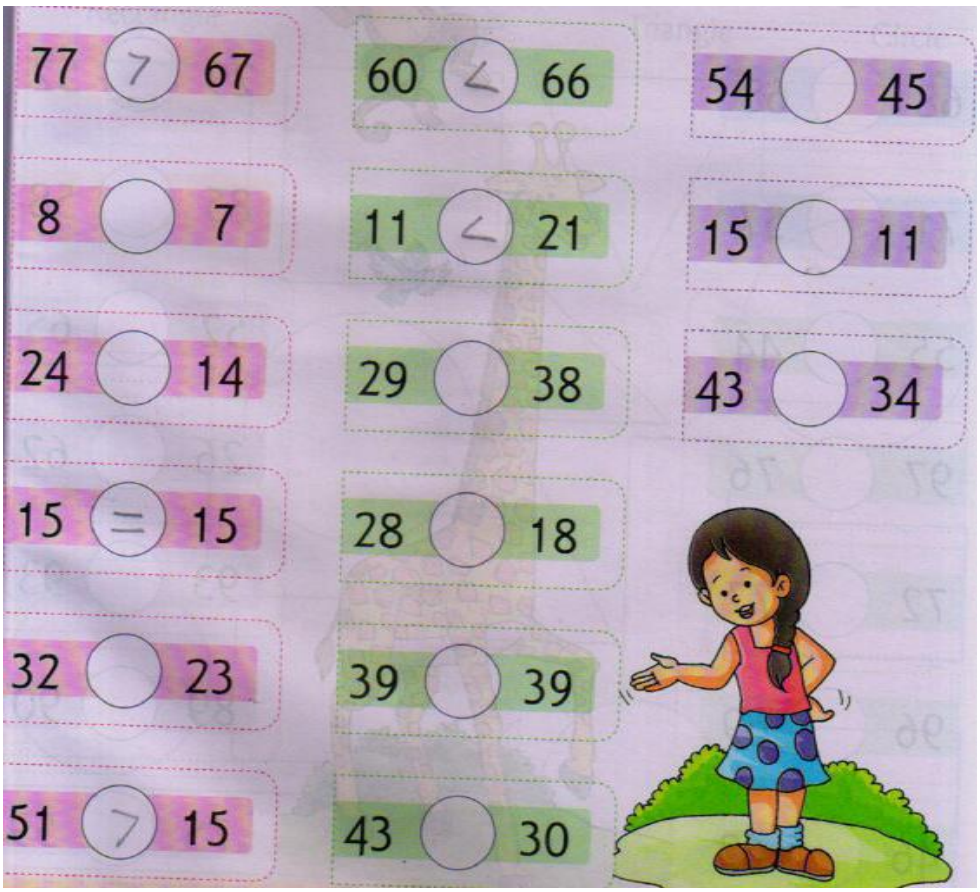

77 > 67	60 < 66	54 ◯ 45
8 ◯ 7	11 < 21	15 ◯ 11
24 ◯ 14	29 ◯ 38	43 ◯ 34
15 = 15	28 ◯ 18	
32 ◯ 23	39 ◯ 39	
51 > 15	43 ◯ 30	

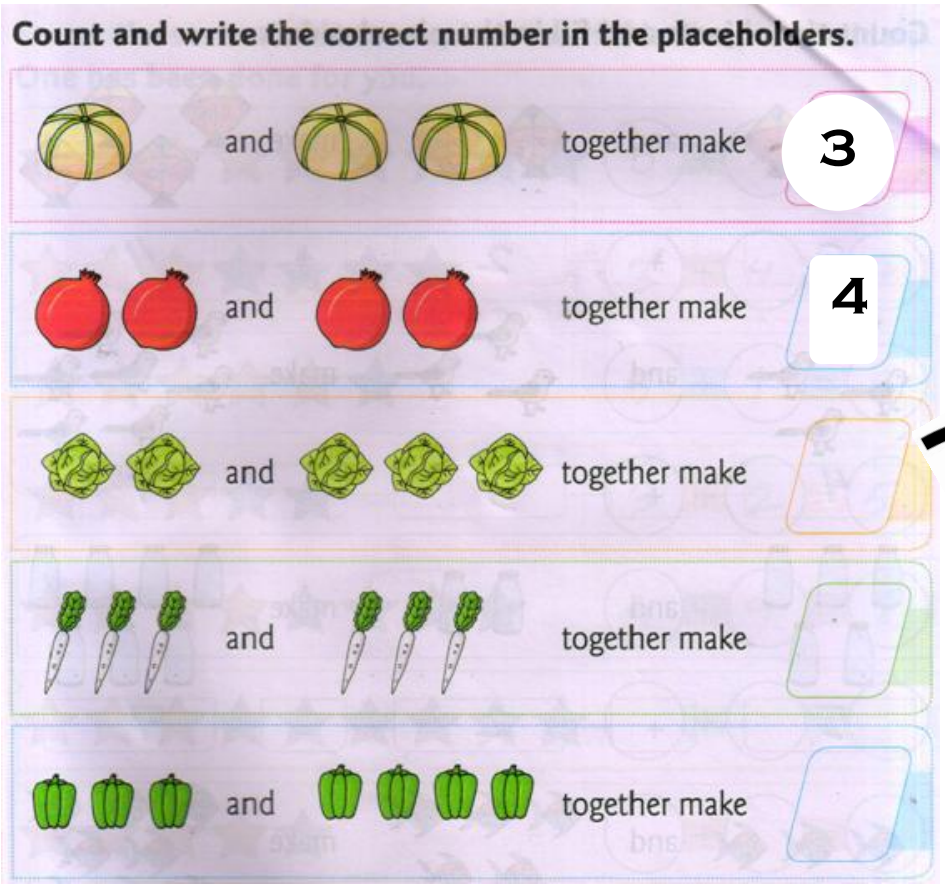

Count and write the correct number in the placeholders.

and	together make	3
and	together make	4
and	together make	
and	together make	
and	together make	

Practices at Home

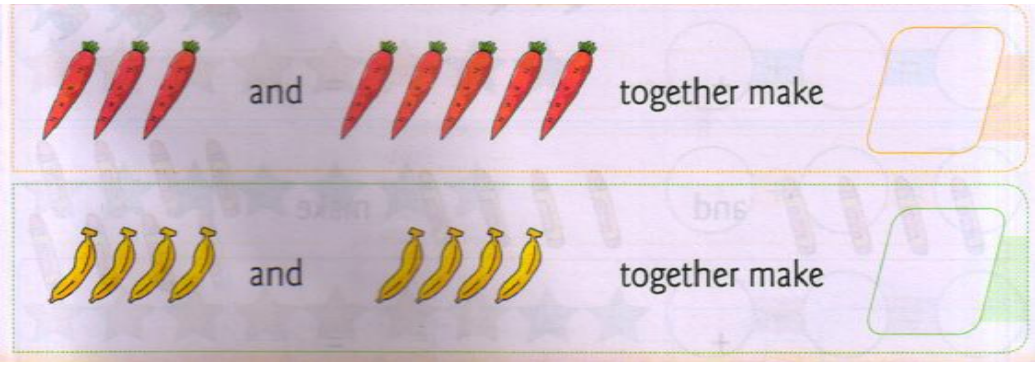

Count the objects and fill in the placeholders.

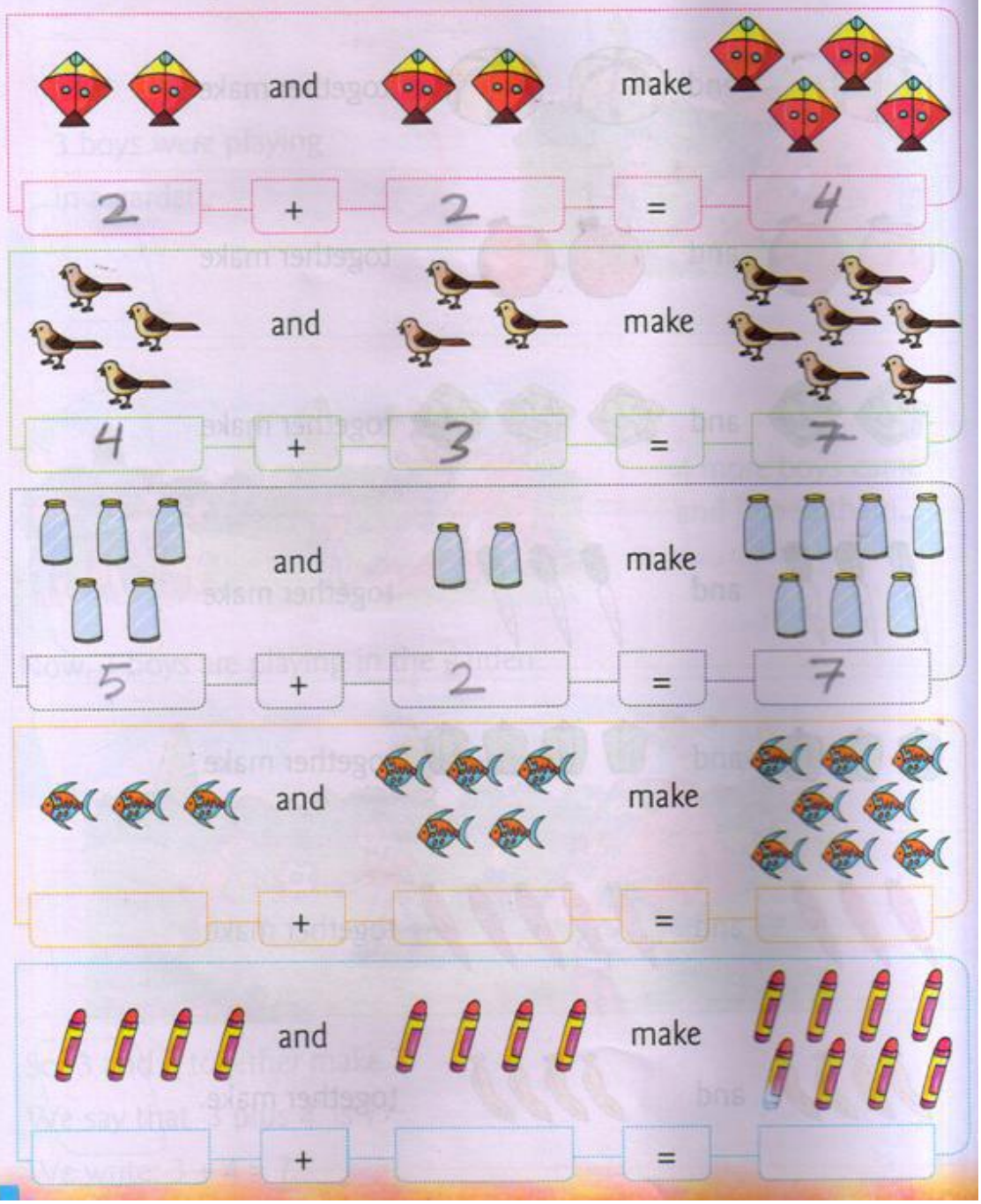

Count the stars of different colour and fill in the placeholders. One has been done for you.

★★★★★★★★★	5 + 4 = 9
★★★★★★★	3 + 4 = 7
★★★★★★	5 + 1 = 6
★★★★★	3 + 2 = 5
★★★★★★★★	4 + 4 = 8
★★★★★★★★★	◯ + ◯ = ◯
★★★★★	◯ + ◯ = ◯
★★★★★★★★	◯ + ◯ = ◯
★★★★★★★	◯ + ◯ = ◯
★★★★★★★★★	◯ + ◯ = ◯

Practices at Home

Draw and colour as many beads as the numbers and fill in the circles. One has been done for you.

2 + 3 = 5	●●●●●
3 + 3 = 6	●●●●●●
4 + 1 = 5	●●●●●

6 + 2 =

5 + 3 =

4 + 4 =

7 + 2 =

5 + 2 =

Practices at home

Count the objects and fill in the placeholders. One has been done for you.

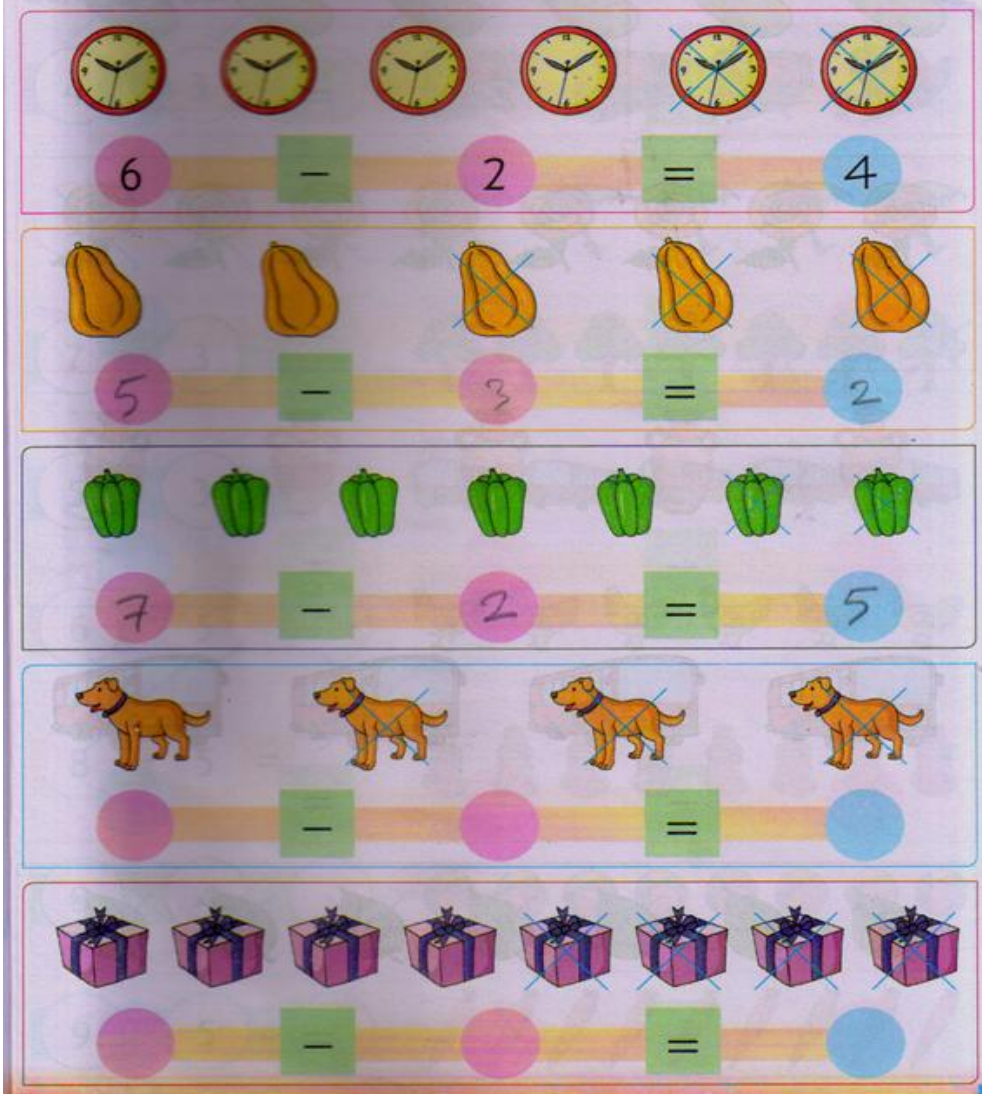

Practices at Home

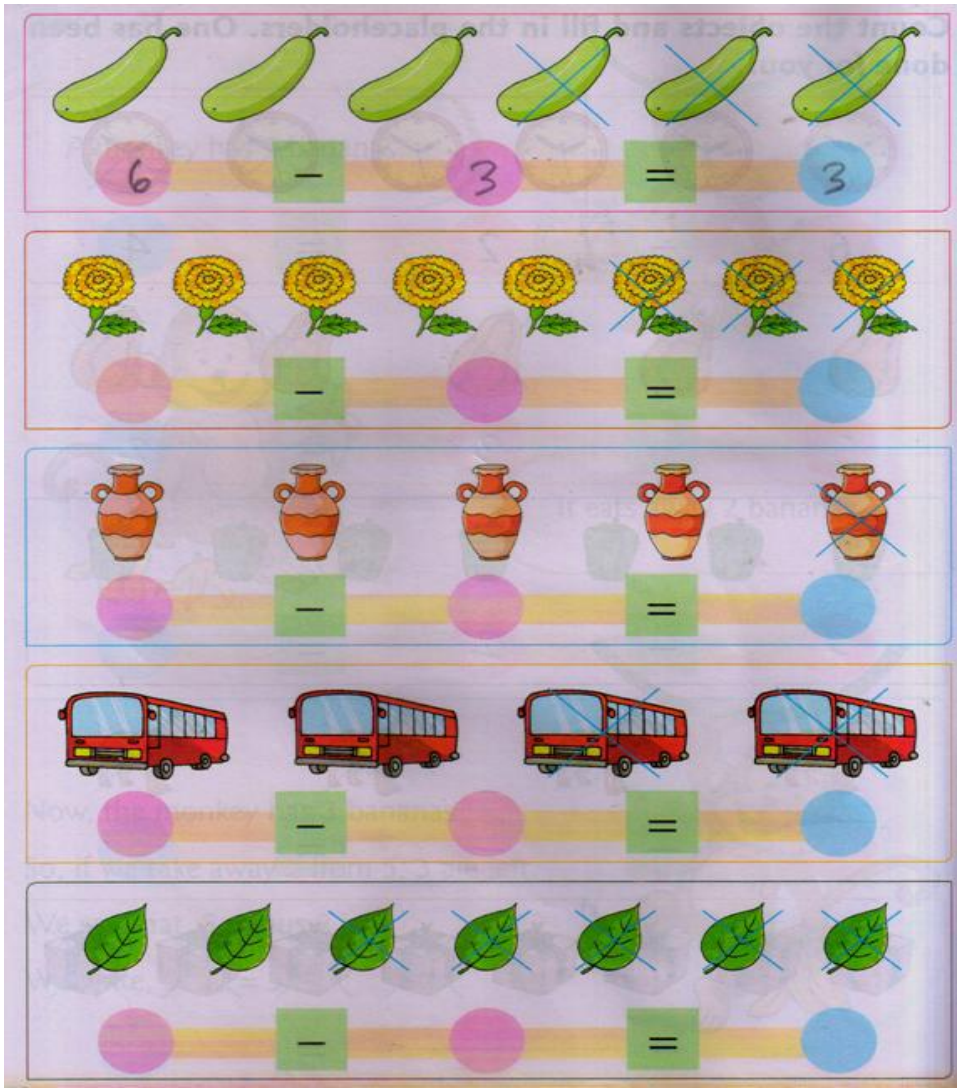

Practices yourself

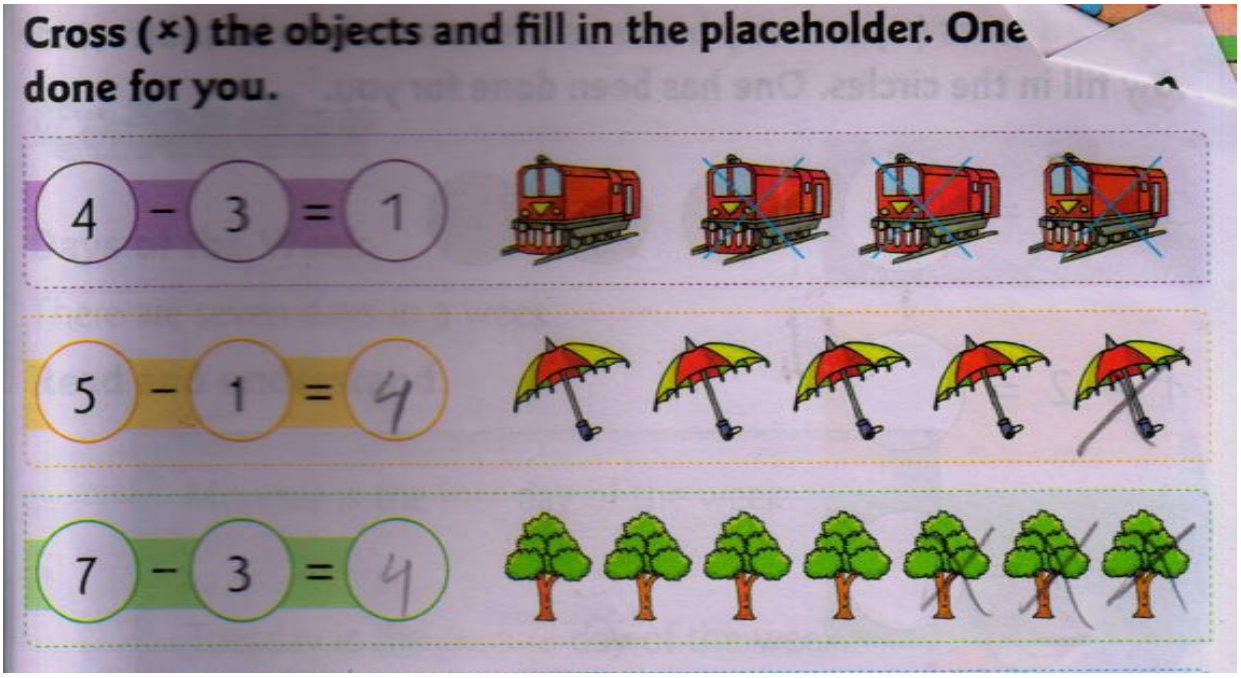

Practice at Home

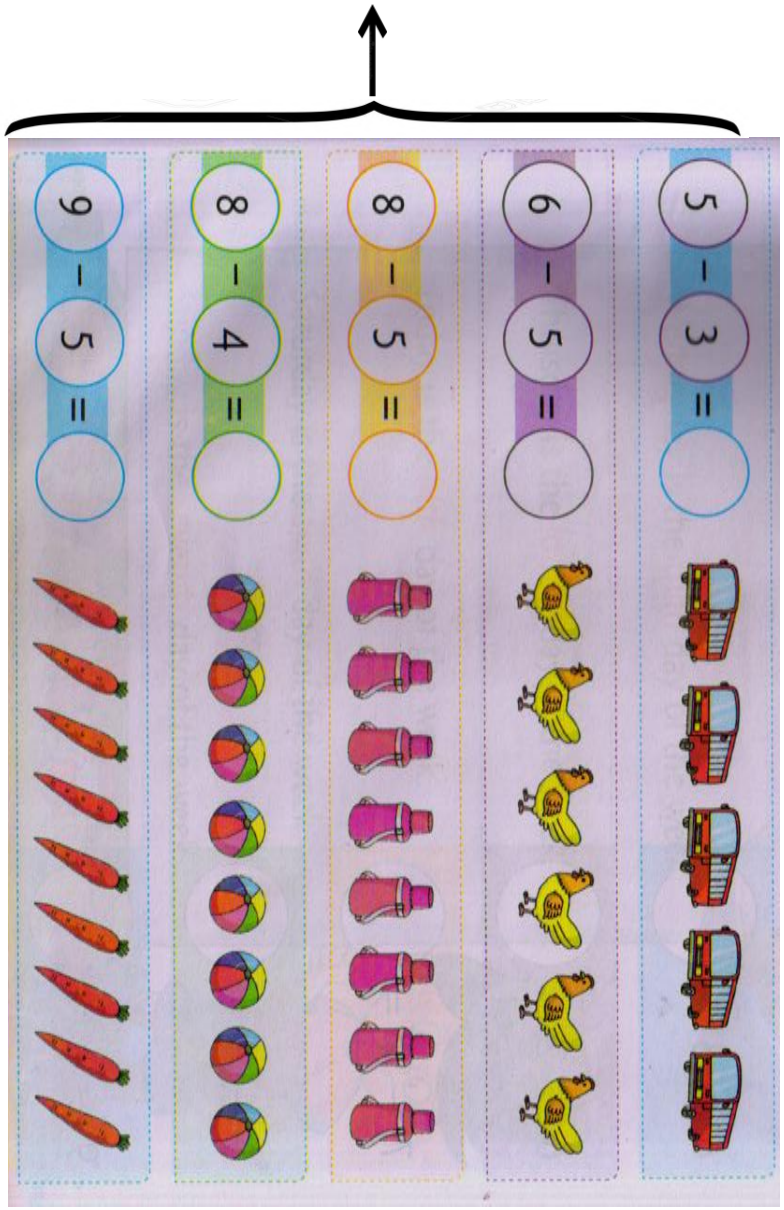