Y1 – Autumn – Block 2 – Step 6 – Number bonds to 10 Answers

Question	Answer
1	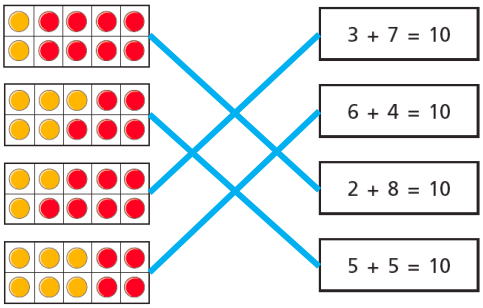
2	a) 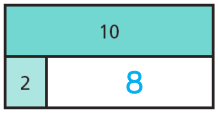 b) 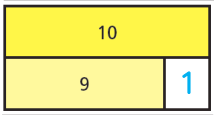 c) 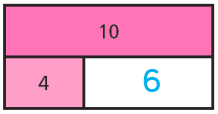 d) 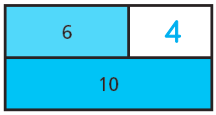
3	3 more children can sit down.
4	Mo has 6 sweets.
5	any two numbers that total 10