Mathematics Quiz ~ 7th Grade

ACADEMIC STANDARD: MEASUREMENT
Finding Areas of Cutout and Shaded Figures
(Benchmark C, Indicator 7b)

Find the area of each shaded region. Justify your answer by showing your work. (Use $\pi = 3.14$.)

1)

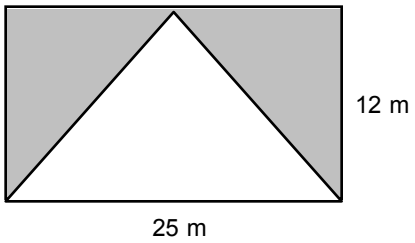

Given: rectangle and triangle

Area: _____

2)

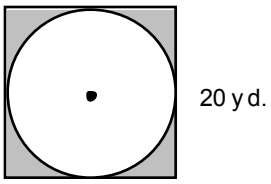

Given: square and circle

Area: _____

3)

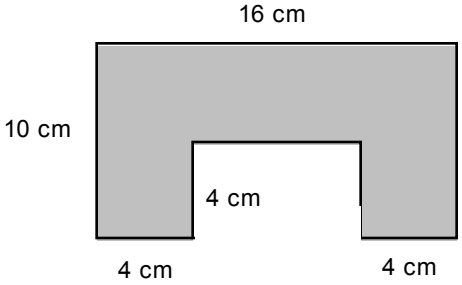

Given: rectangle and rectangular cutout

Area: _____

4)

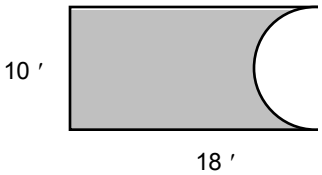

Given: rectangle and circular cutout

Area: _____

WRITTEN RESPONSE QUESTION:

5)

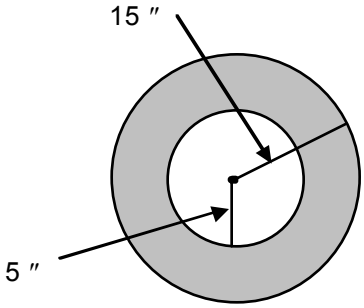

Find the shaded area. Justify your answer by showing all your work.

NAME: _____ **Date:** _____ **Score:** _____

© 2006 Wolfson Educational Services