8

Name _____ Date _____

1. The numbers shown are estimates for each situation. For each situation, match the number that best completes the statement.

29.45	The library lends about _____ books for each cardholder each year.
30	Miss Song works about _____ hours each week.
29.5	The next highway exit is about _____ kilometers away.

2. Round 7.209 to each given place. Show your thinking on the number line.

   a.

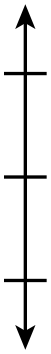

Nearest one

7.209 ≈ _____

© Great Minds PBC

b.

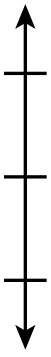

Nearest tenth

7.209 ≈ _____

c.

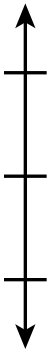

Nearest hundredth

7.209 ≈ _____

---

3. Round 19.206 to each given place value.

a. Nearest ten

19.206 ≈ _____

b. Nearest one

19.206 ≈ _____

c. Nearest tenth

19.206 ≈ _____

d. Nearest hundredth

19.206 ≈ _____

© Great Minds PBC