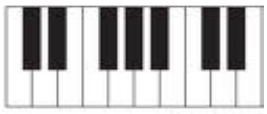

Level 5 Practice Test 2017-2020

1. Write the indicated key signatures.

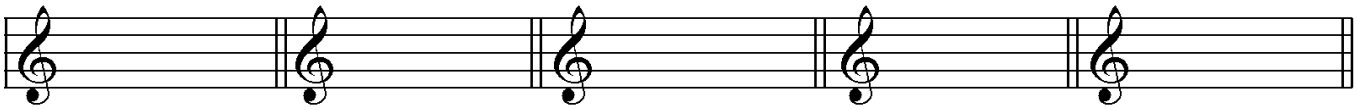

e minor | G Major | F Major | D Major | a minor

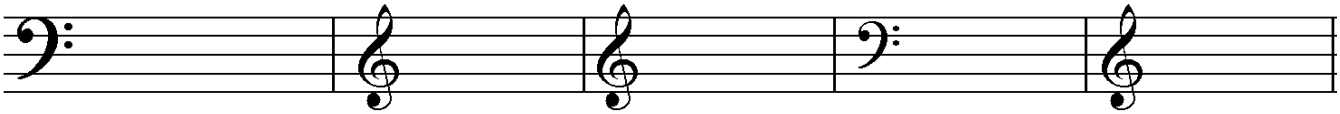

G Major | D Major | F Major | a minor | e minor

2. A. Write the dynamic symbols from the box in order from **SOFTEST** to **LOUDEST**.

1. _____ 2. _____ 3. _____ 4. _____ 5. _____ 6._____

B. Which term from the box shows the same meaning as the order of the dynamic symbols written above? _____

C. Which term from the box shows the opposite meaning? _____

cresc.	*dim.*
mp	*f*
mf	*p*
ff	*pp*

3. Match the definition to the correct term in the first column.

_____ phrase	a. gradually slower
_____ *a tempo*	b. musical sentence
_____ D.C. *al fine*	c. broken chord
_____ arpeggio	d. return to original speed
_____ D.S. *al fine*	e. go back to the sign and play until “fine” or the end
_____ *ritardando*	f. go back to the beginning and play until “fine” or the end

Copyright © 2017 National Federation of Music Clubs
All Rights Reserved

4.

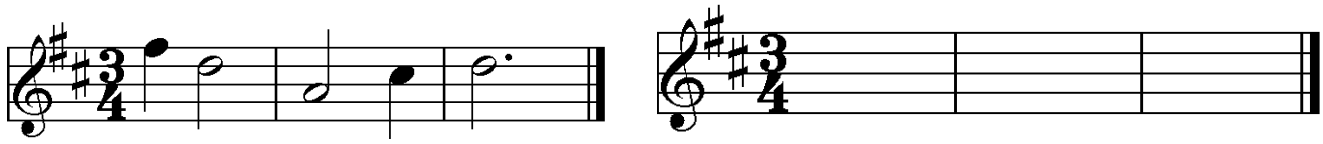

Transpose this melody **DOWN** one octave.

5.

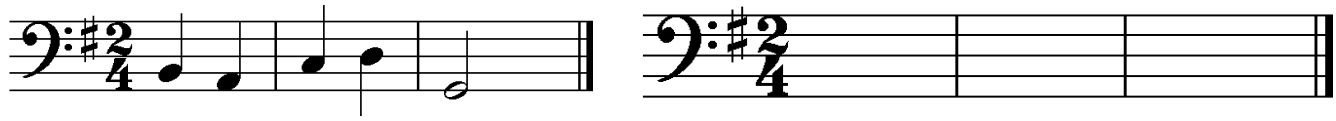

Transpose this melody **UP** one octave.

6.

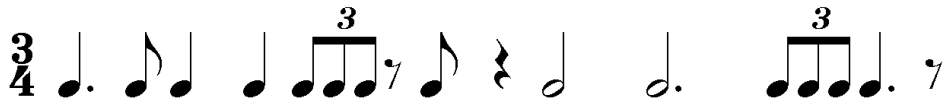

Add **bar lines**, including a **double bar line**, to make measures of **3/4 time**.

7.

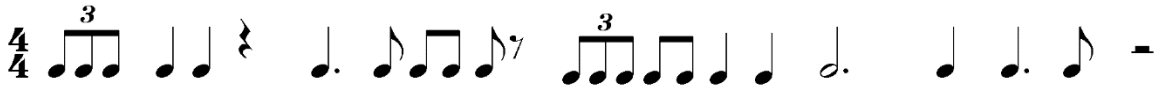

Add **bar lines**, including a **double bar line**, to make measures of **4/4 time**.

8. Label the triads with the letter name and whether it is **Major** or **minor**.

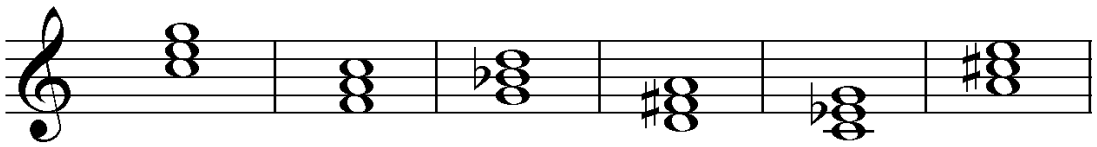

Ex. **C Major** _____ _____ _____ _____ _____

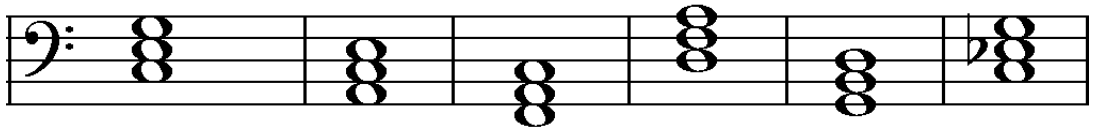

Ex. **C Major** _____ _____ _____ _____ _____

9. A. How many categories of orchestral instruments are there? _____

B. Name the categories of orchestral instruments

_____

10.

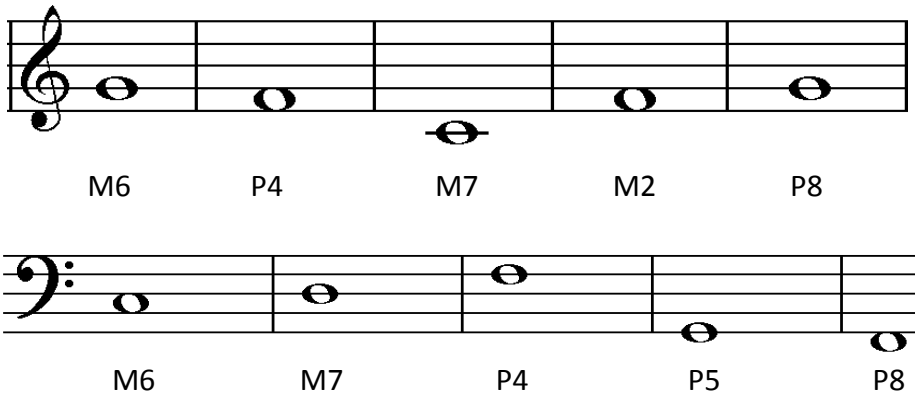

Write the requested interval **ABOVE** the given note.

11.

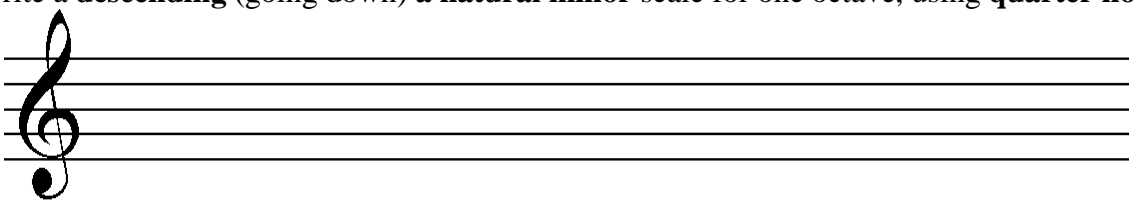

Write a **descending** (going down) **a natural minor** scale for one octave, using **quarter notes.**

12.

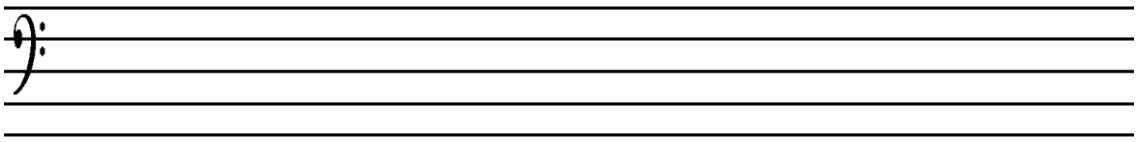

Write an **ascending** (going up) **e natural minor** scale for one octave, using **half notes.**

13. A. Write the dynamic symbols from the box in order from **LOUDEST** to **SOFTEST**.

1. _____ 2. _____ 3. _____ 4. _____ 5. _____ 6._____

B. Which term from the box shows the same meaning as the order of the dynamic symbols written above? _____

C. Which term from the box shows the opposite meaning? _____

cresc.	*dim.*
mp	***f***
mf	***p***
ff	***pp***