Name _____ Date _____ HR Teacher _____

Social Studies: Map Quiz

Label each line as a line of **latitude** or a line of **longitude.**

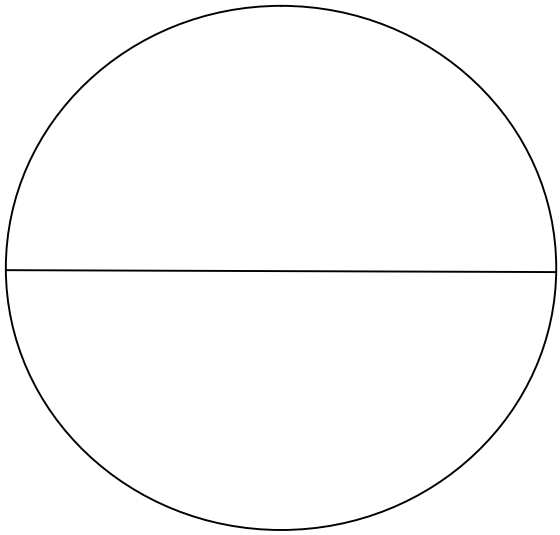

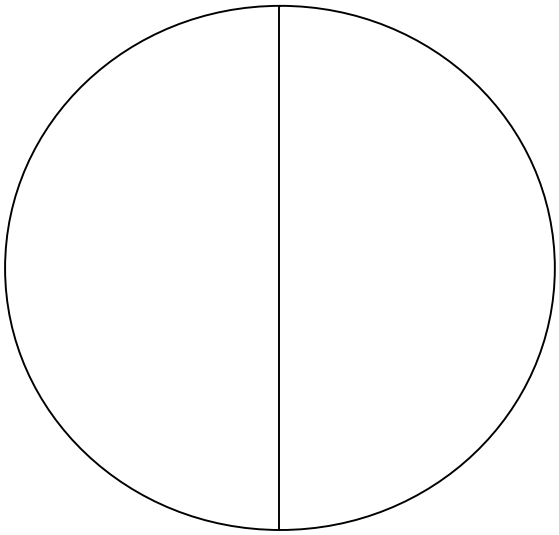

Draw a line that represents the **Equator and Prime Meridian**, and their degree measures.

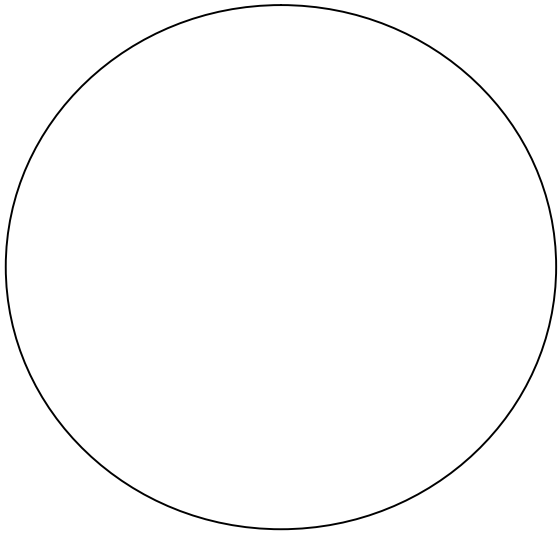

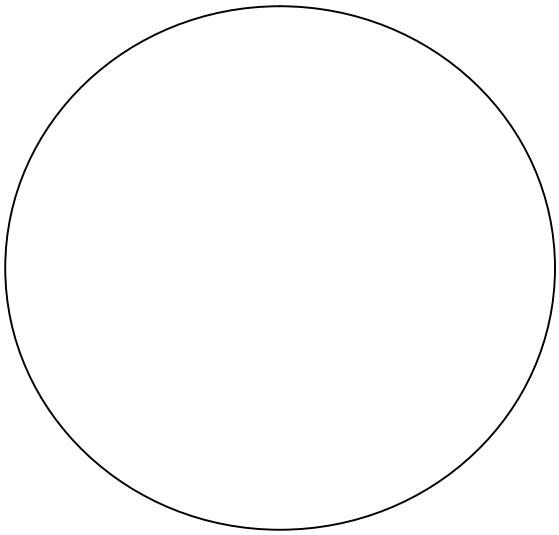

1. Lines of latitude are like the:
   a. Prime Meridian b. Equator

2. Lines of longitude are like the:
   a. Prime Meridian b. Equator

3. Why are lines of latitude, longitude, the Equator, and Prime Meridian called imaginary lines?
   _____

Name _____ Date _____ HR Teacher _____

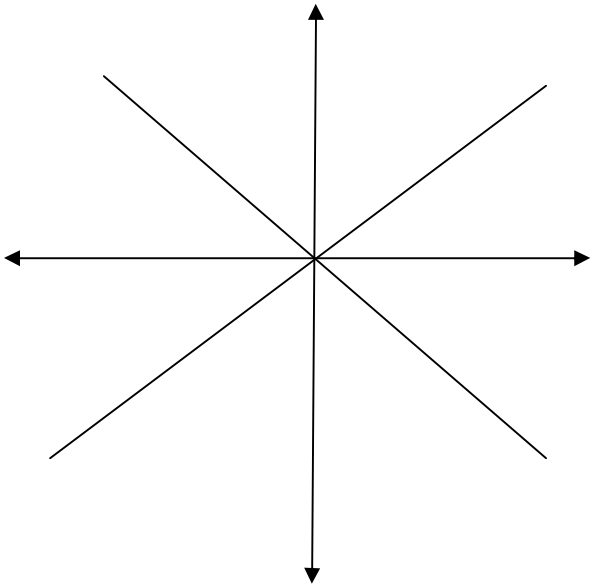

Label the Compass Ross with the Cardinal and Intermediate Directions.

Word Bank

-North

-South

-East

-West

-Northwest -Northeast

-Southeast -Southwest

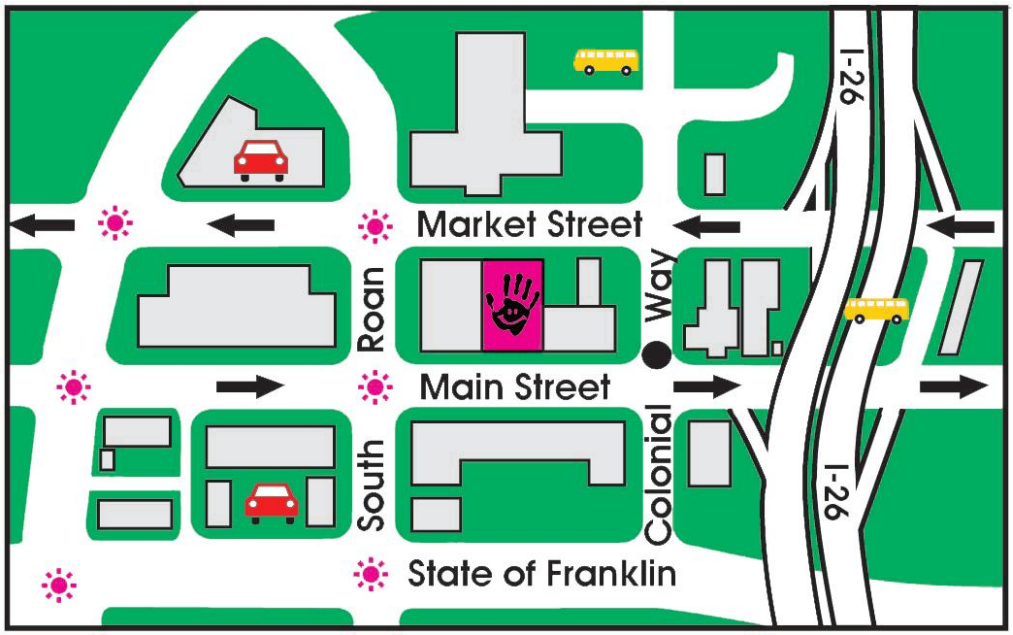

www.slowfamilyonline.com

1. Go north on South Roan and turn right. What street are you on? _____
2. Go south on Colonial Way and make a left. What street are you on? _____
3. You are traveling west on Market Street. What color is the car that you see? _____
4. You are traveling south on Interstate 26, what three streets will you cross over?

   _____

Name _____ Date _____ HR Teacher _____

Answer Key

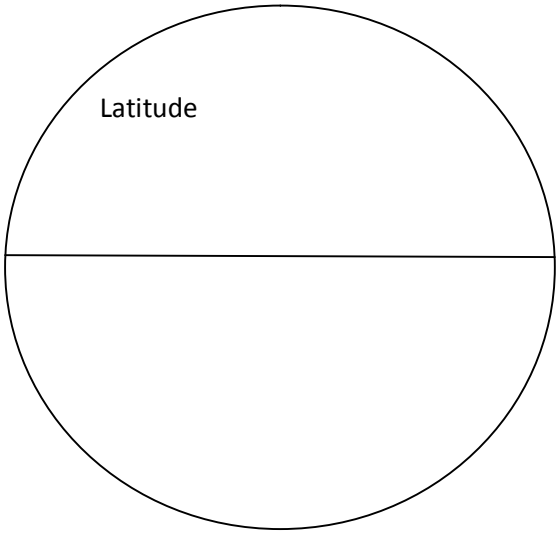

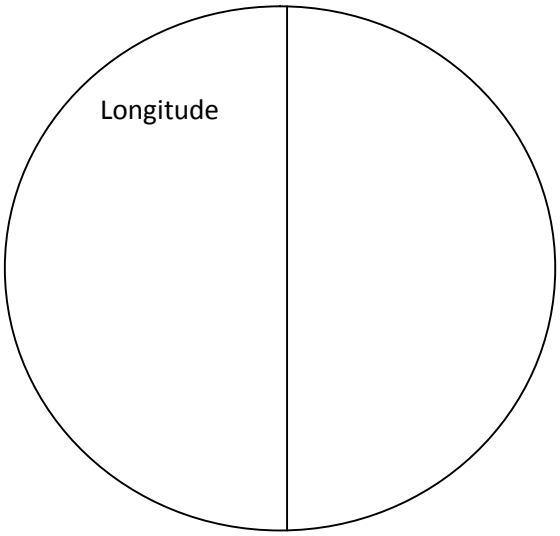

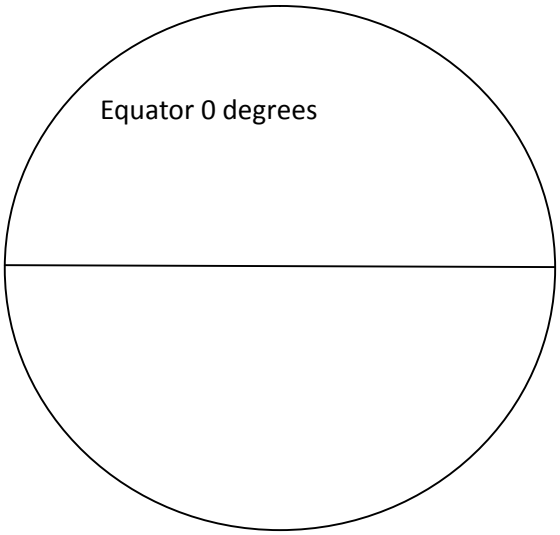

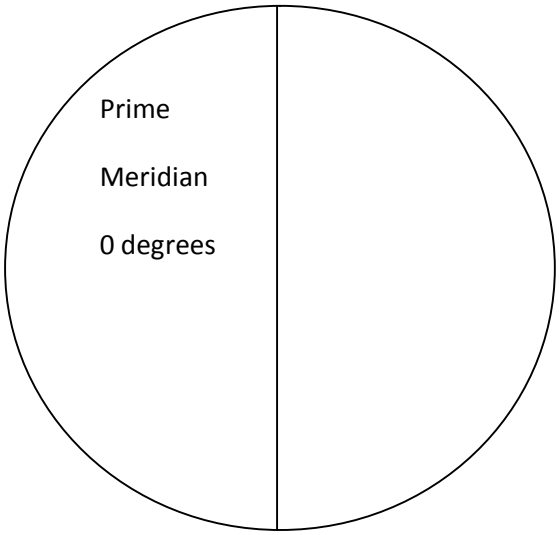

4. Lines of latitude are like the:
   a. Prime Meridian ***b. Equator***

5. Lines of longitude are like the:
   a. ***Prime Meridian*** b. Equator

6. Why are lines of latitude, longitude, the Equator, and Prime Meridian called imaginary lines?
   They are there but you cannot see them.

Name _____ Date _____ HR Teacher _____

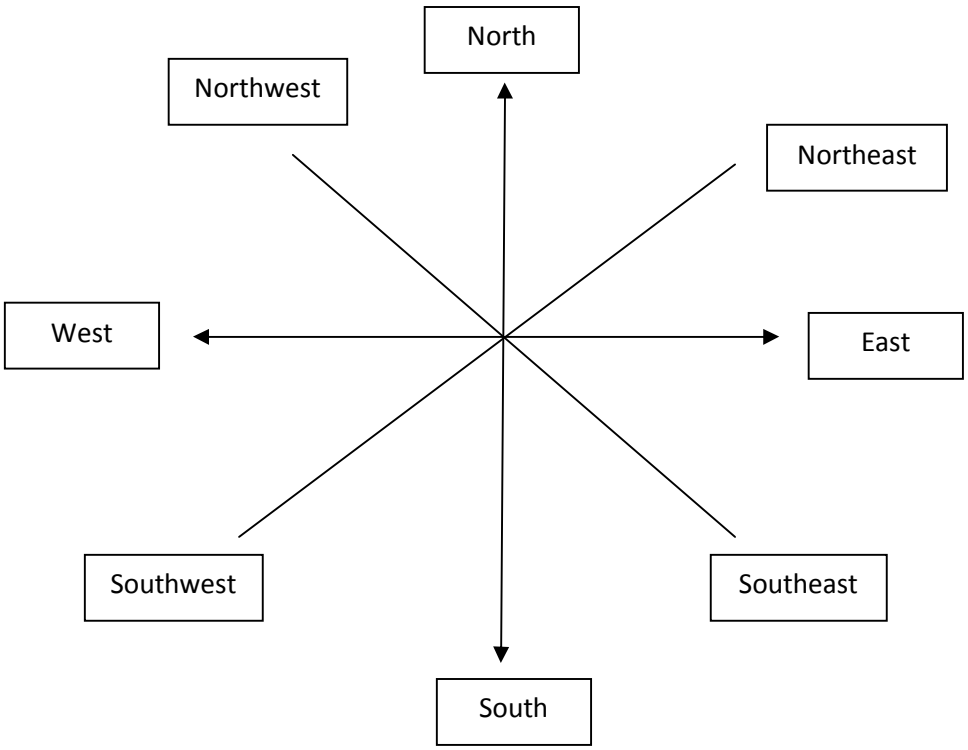

1. Market Street
2. State of Franklin
3. Red
4. Market Street, Main Street, State of Franklin