Garia Academy (Model)
An English Medium Co-Educational Senior Secondary School
HQ. Garia Hathai, Atharabla
Udaipur, Gomati, Tripura
Class – Kg: -II,

Subject – Mathematic Assignment Question & Solved Answer

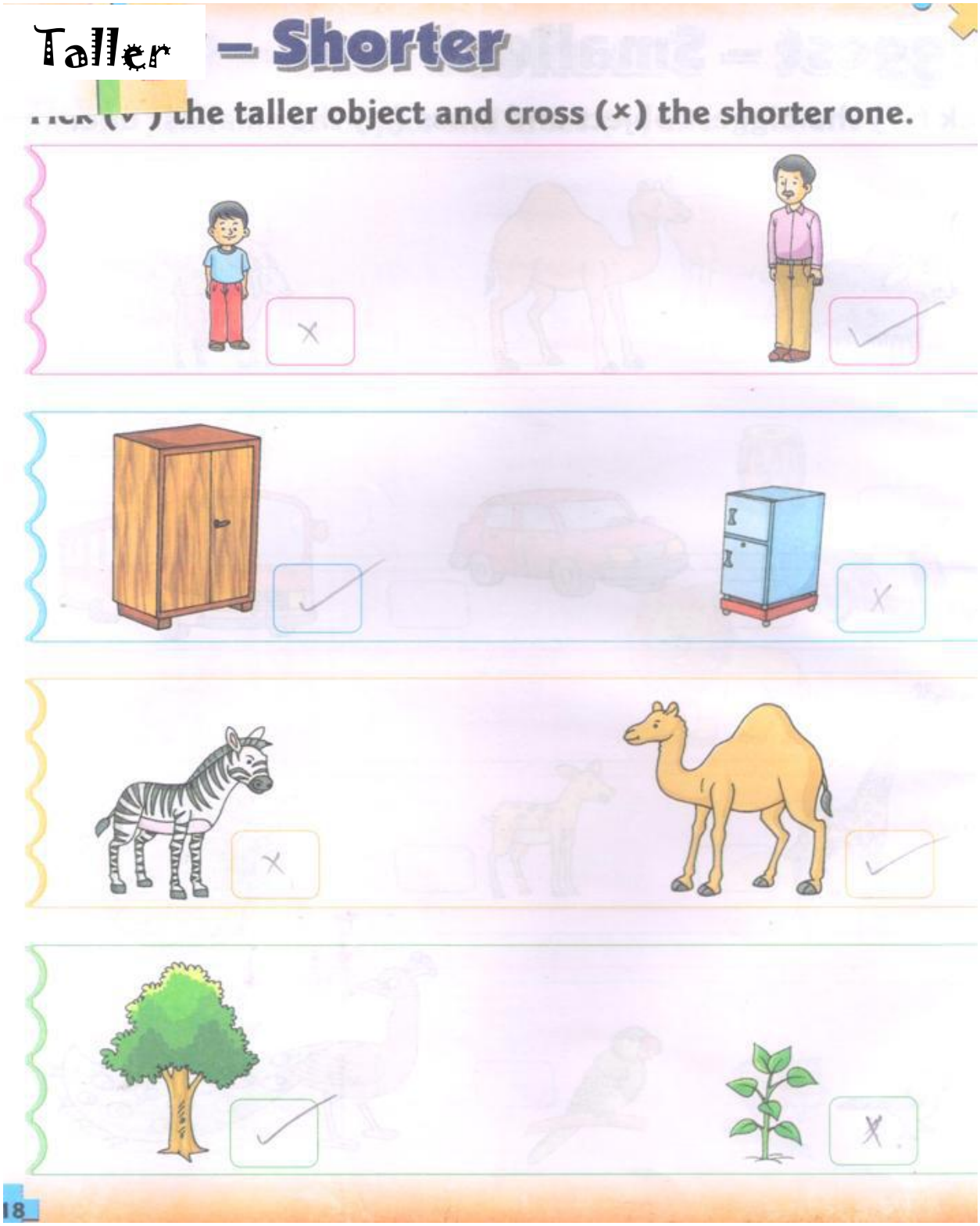

Tallest – Shortest

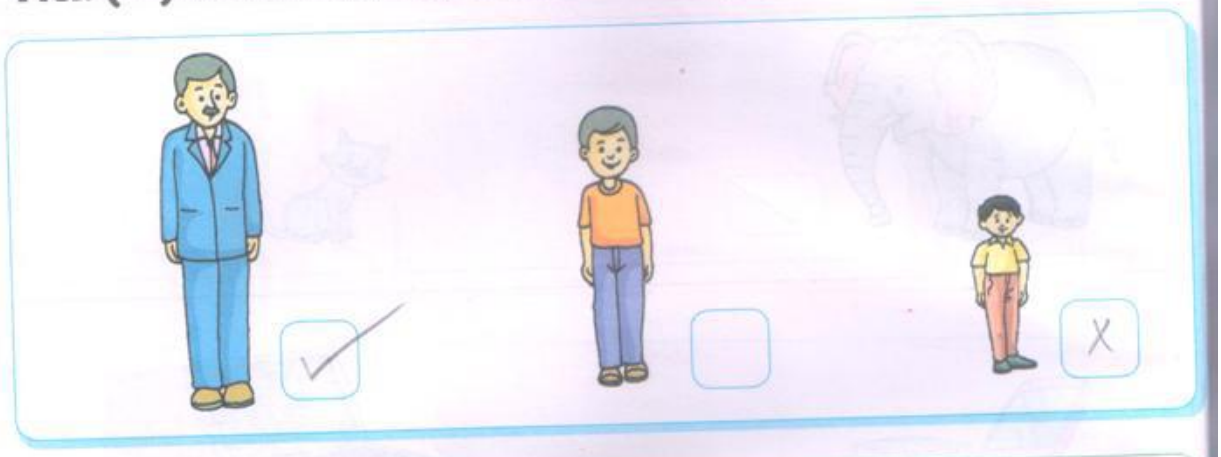

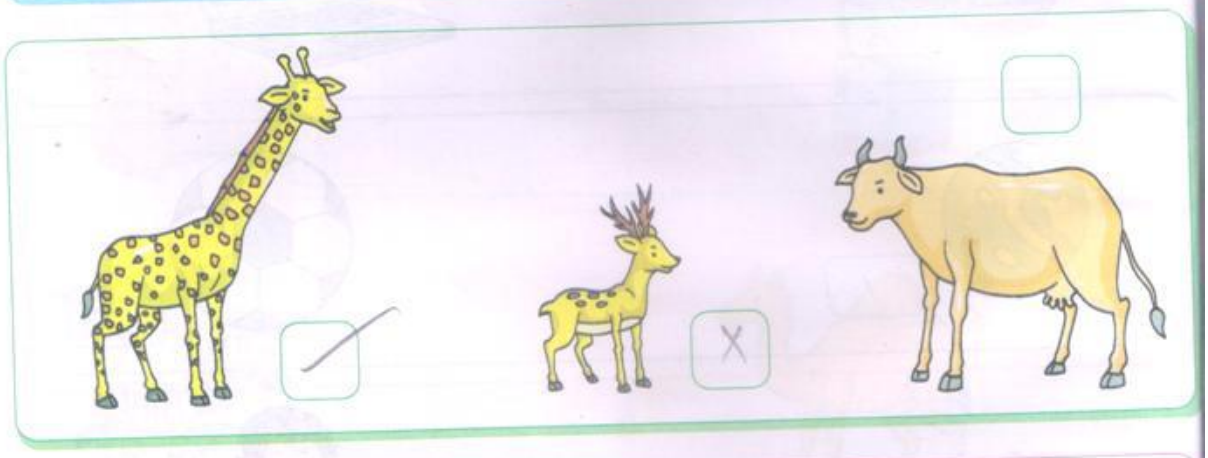

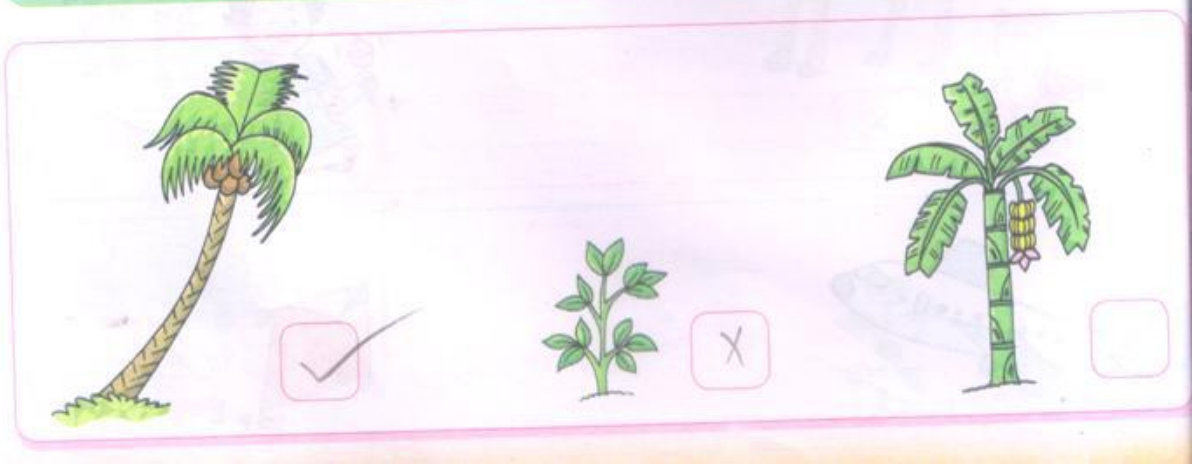

Tick (✓) the tallest object and cross (×) the shortest one.

Heaviest – Lightest

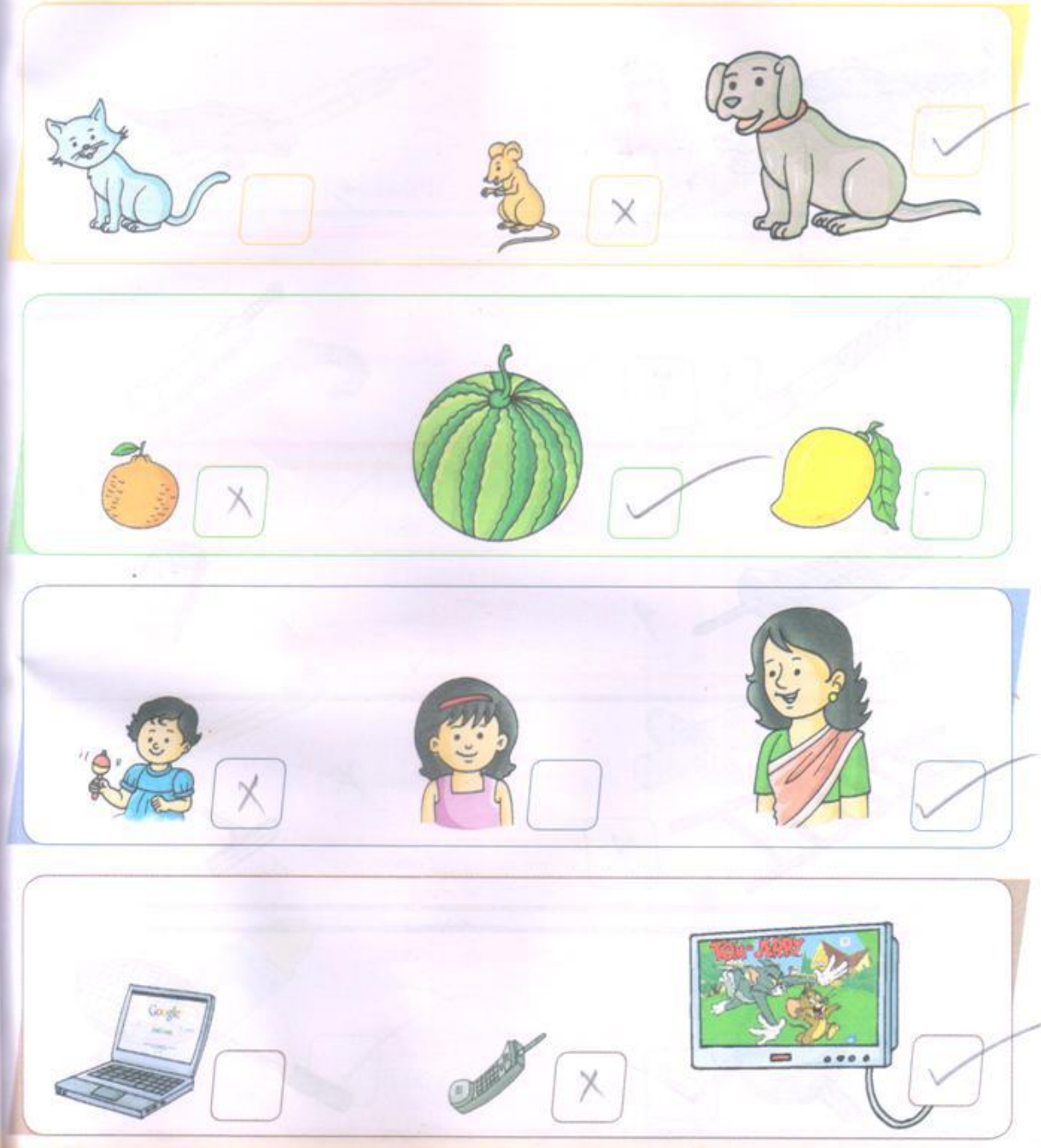

Tick (✓) the heaviest object and cross (×) the lightest one.

Heavier – Lighter

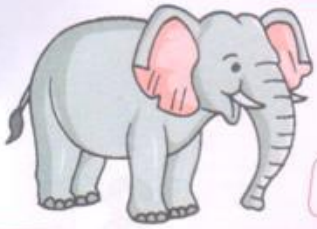

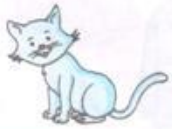

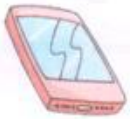

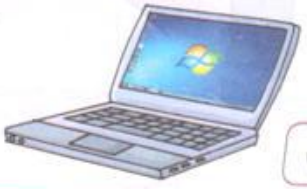

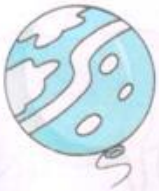

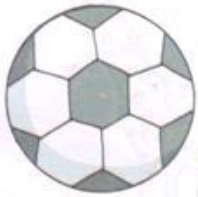

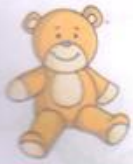

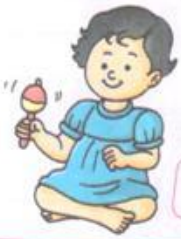

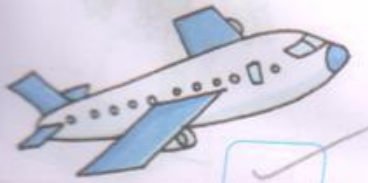

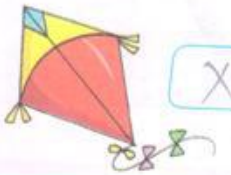

Tick (✓) the heavier object and cross (×) the lighter one.

Longer – Shorter

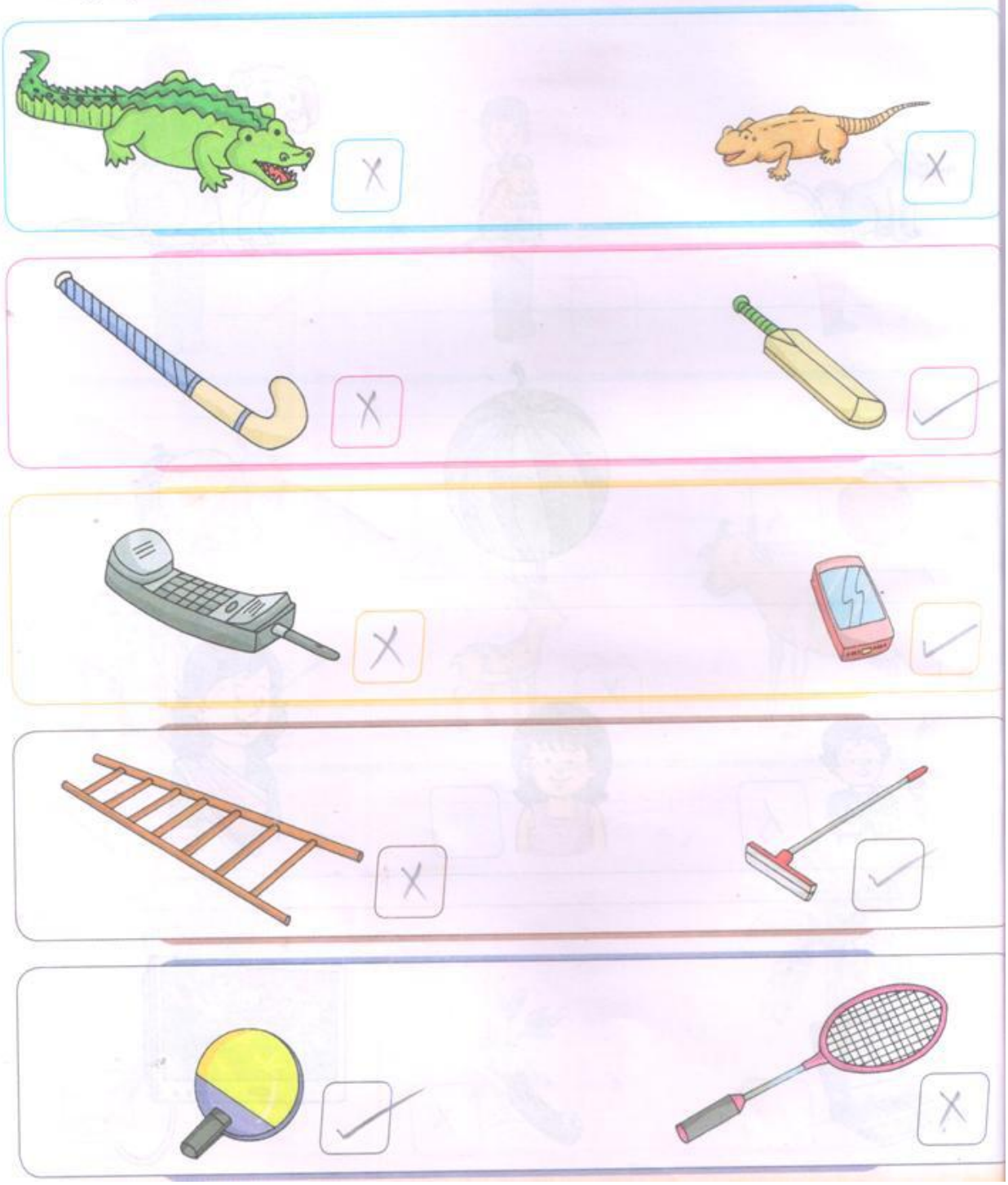

Tick (✓) the shorter object and cross (×) the longer one.

Thicker – Thinner

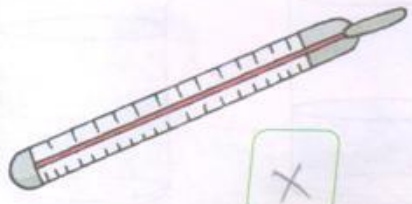

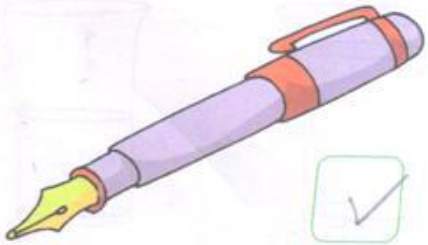

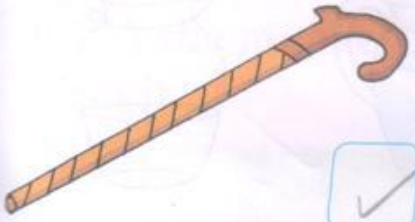

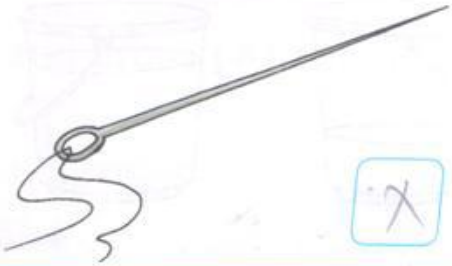

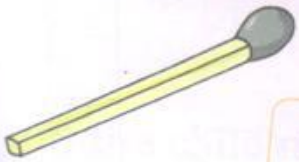

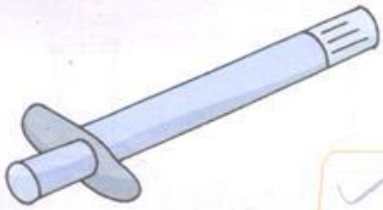

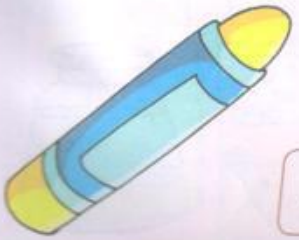

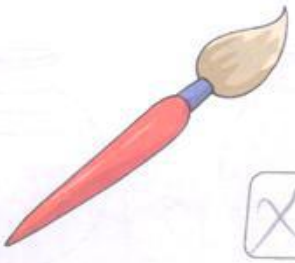

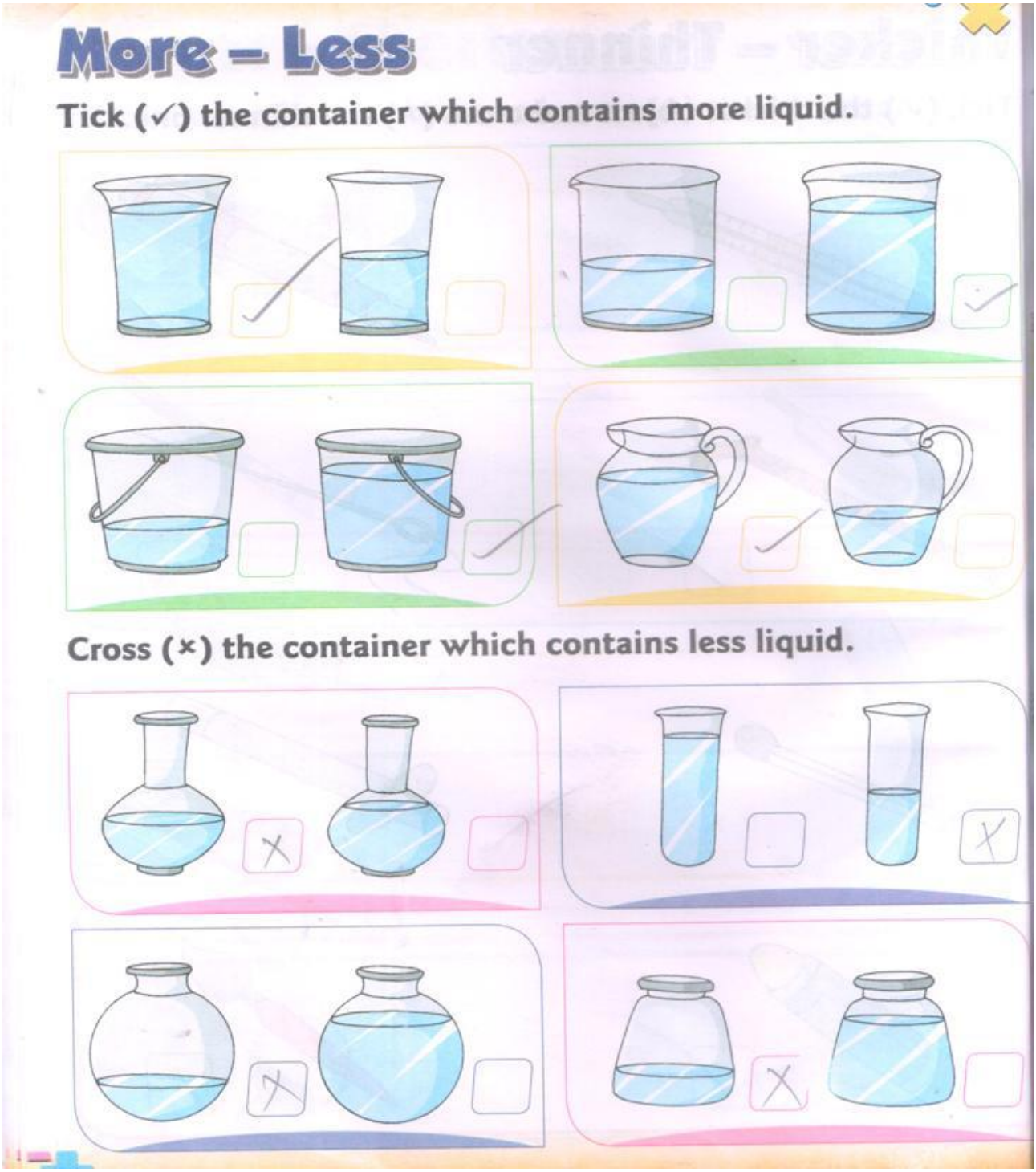

Tick (✓) the thicker object and cross (×) the thinner one.

More – Less

Tick (✓) the container which contains more liquid.

Cross (×) the container which contains less liquid.

Q.H. Write the number 51 to 70.

Q.I. Write the numbers name 51 to 70.

Q.J. Write the multiplication Table of '6 & 7'.